Memory Lane quiz - instructions

- The next slide is a map of Bebington, on which various places are marked.
- The slides after that show pictures taken close to those locations.
- The challenge is to try and work out which places the pictures belong to, using as few of the pictures from each location as possible.
- Some of the places are pretty obscure!
- The answers are given on the last slide.

Memory Lane map

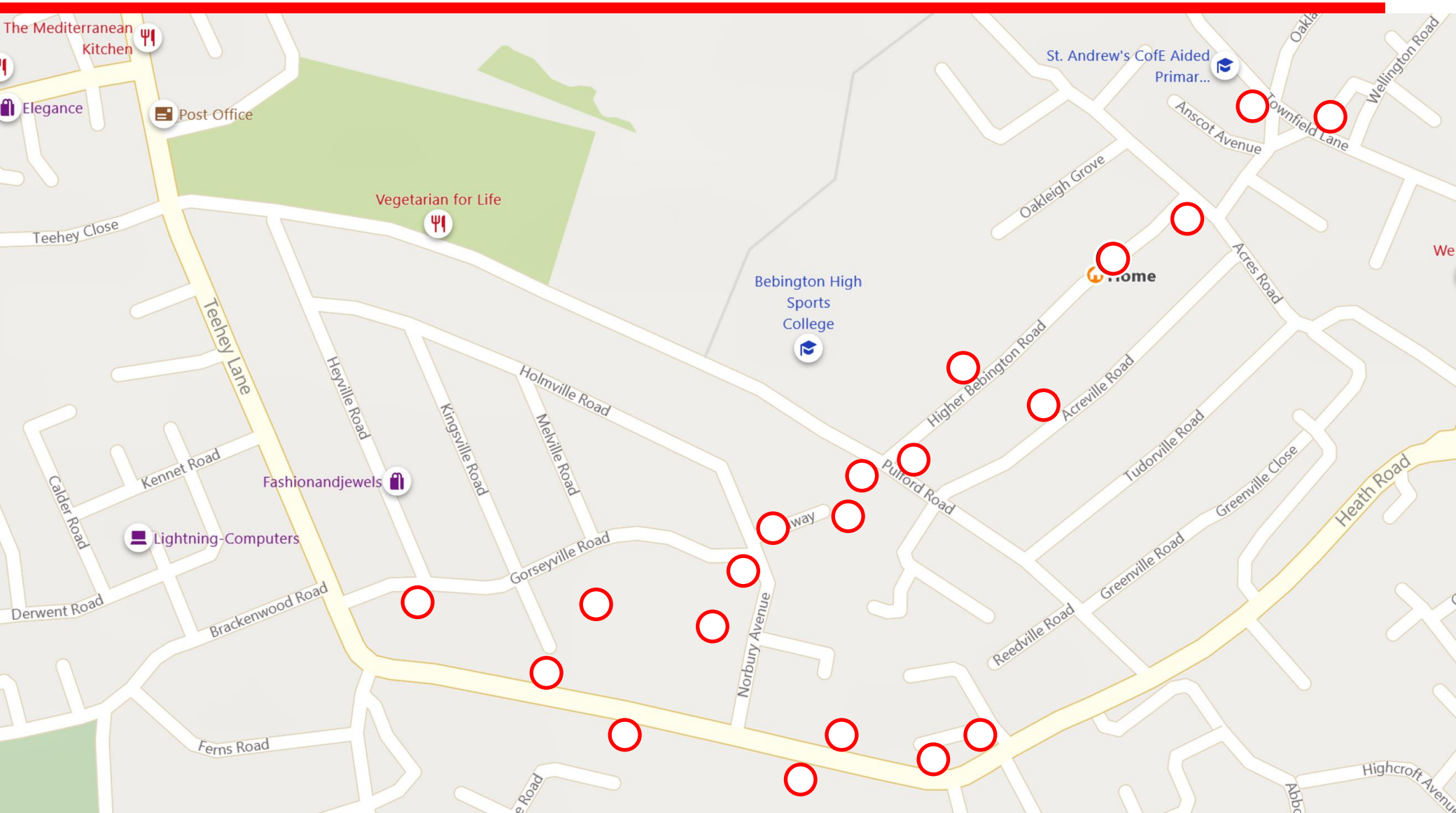

Location A

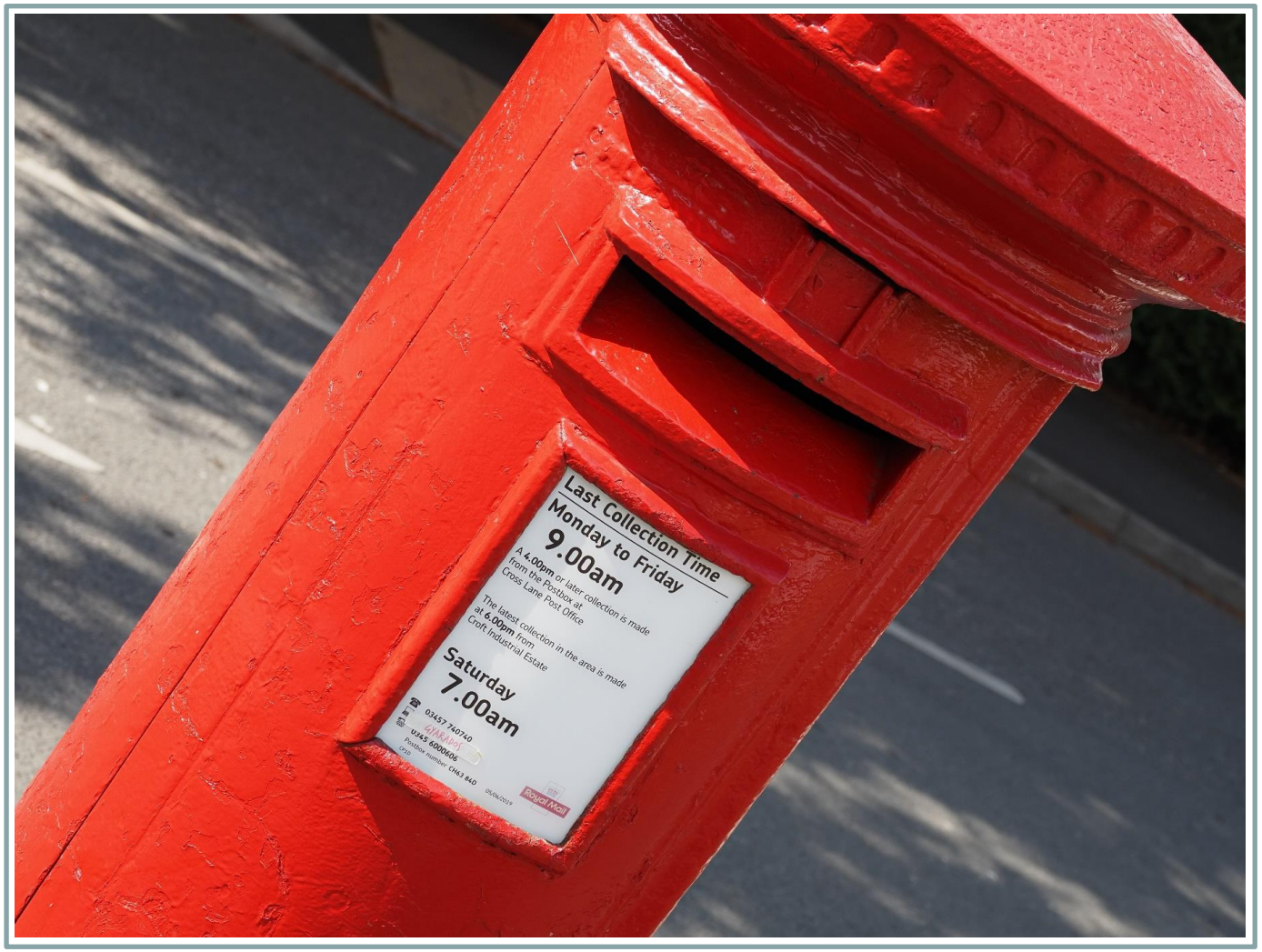
Last Collection Time
Monday to Friday
9.00am
A 4.00pm or later collection is made from the Postbox at Cross Lane Post Office
The latest collection in the area is made at 6.00pm from Croft Industrial Estate
Saturday
7.00am
03457 740740
0345 6000606
Postbox number LH43 8AD
Royal Mail

Location A

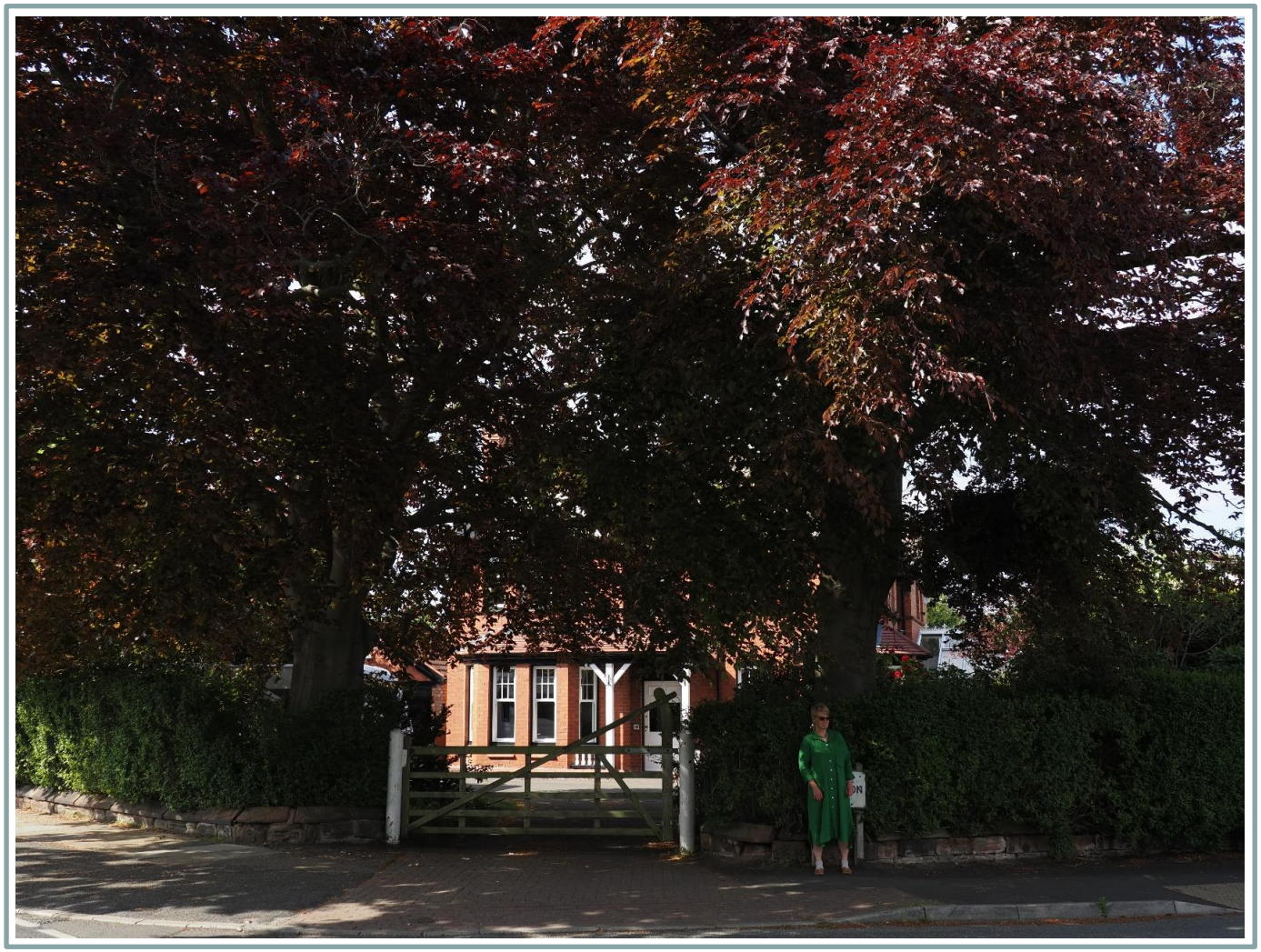

Location A

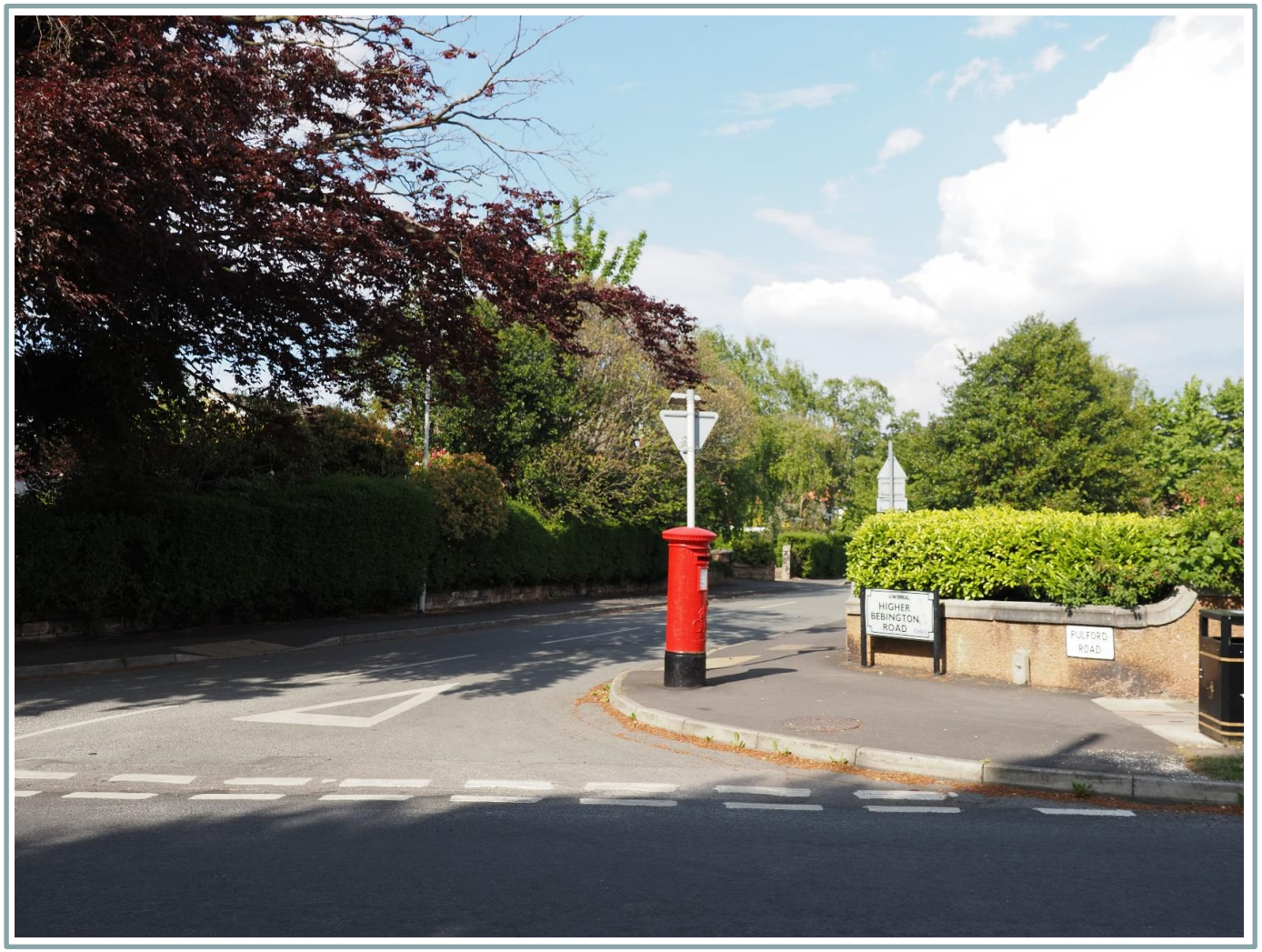

Location B

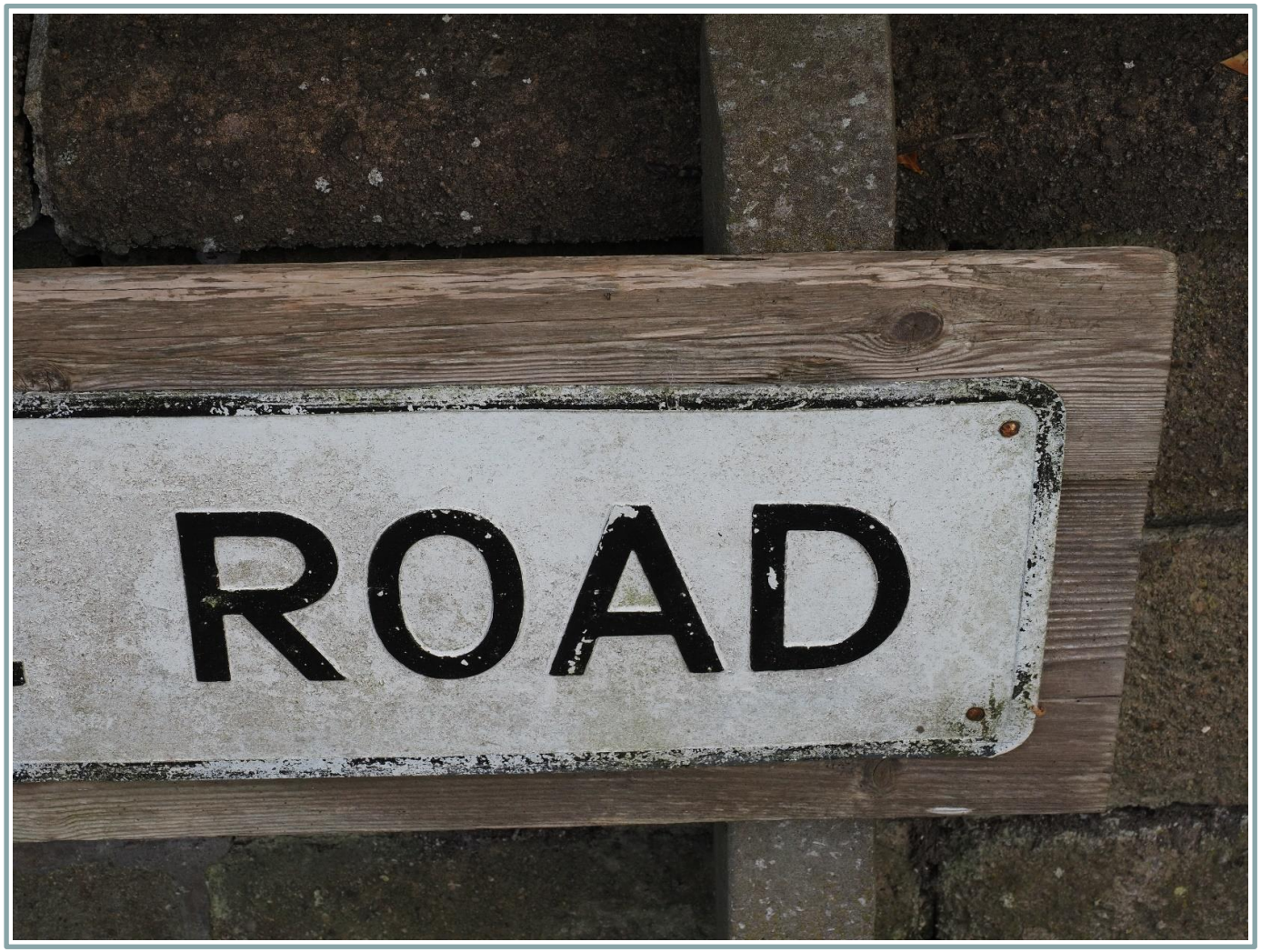

Location B

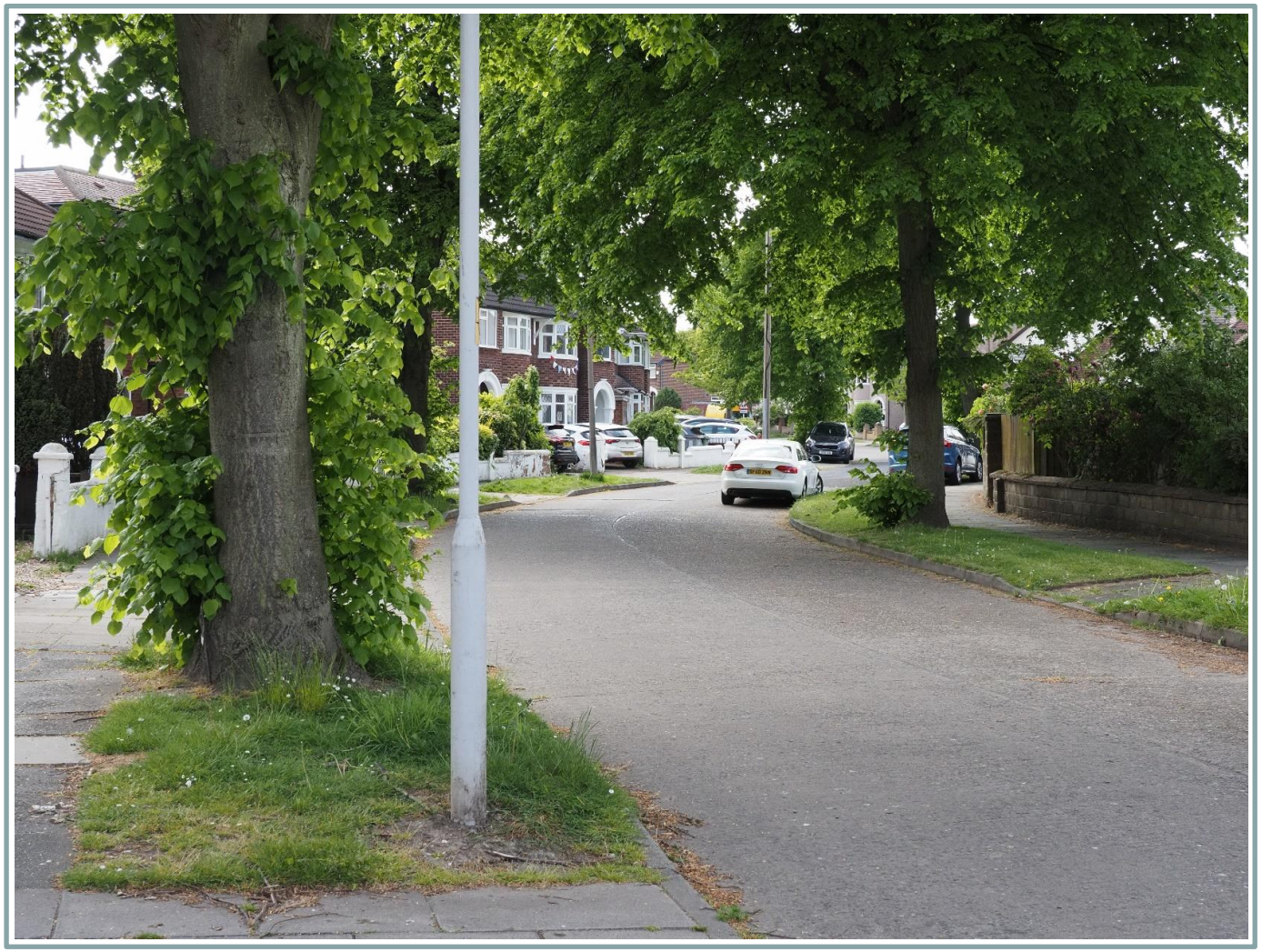

Location B

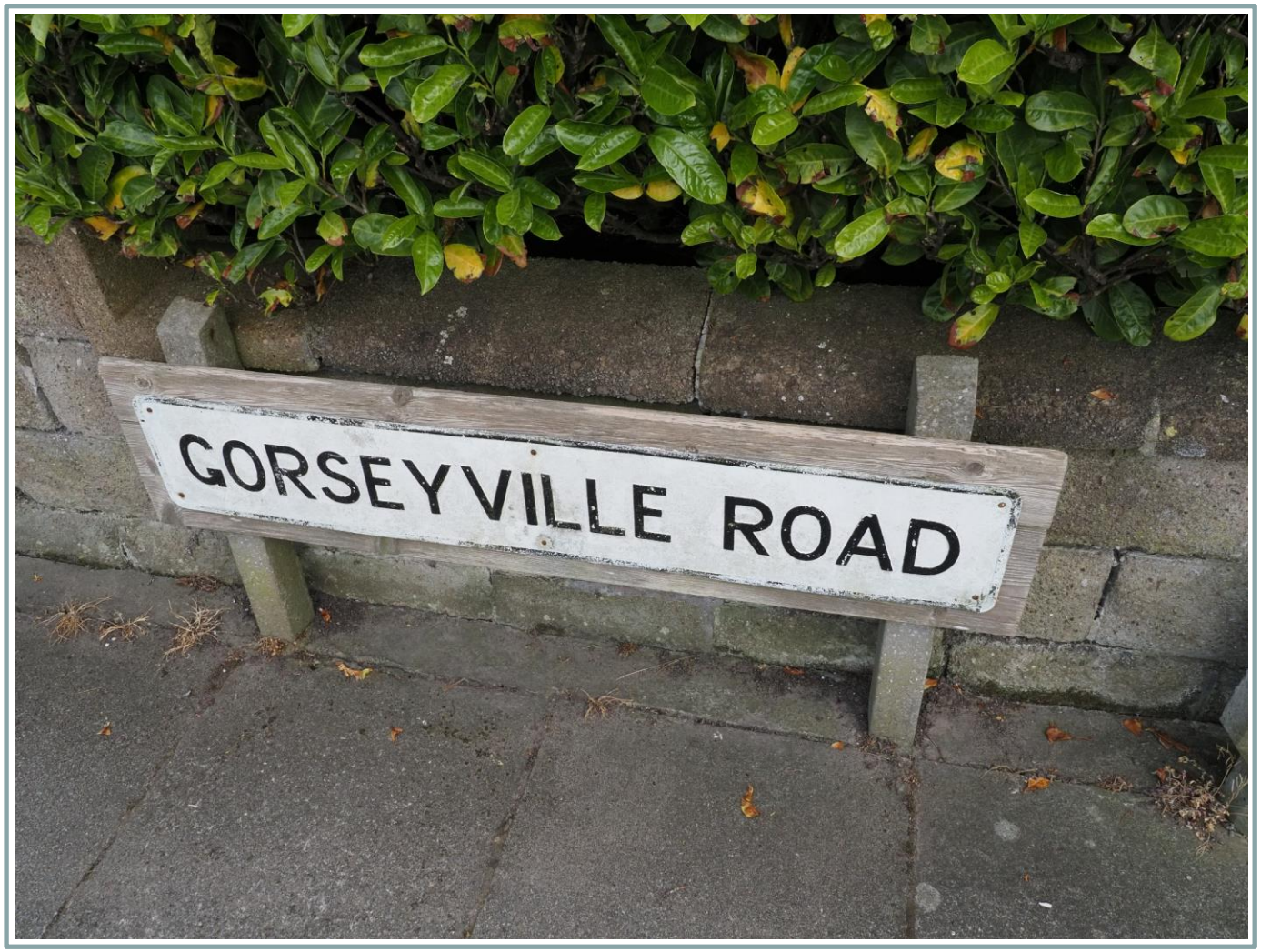

Location C

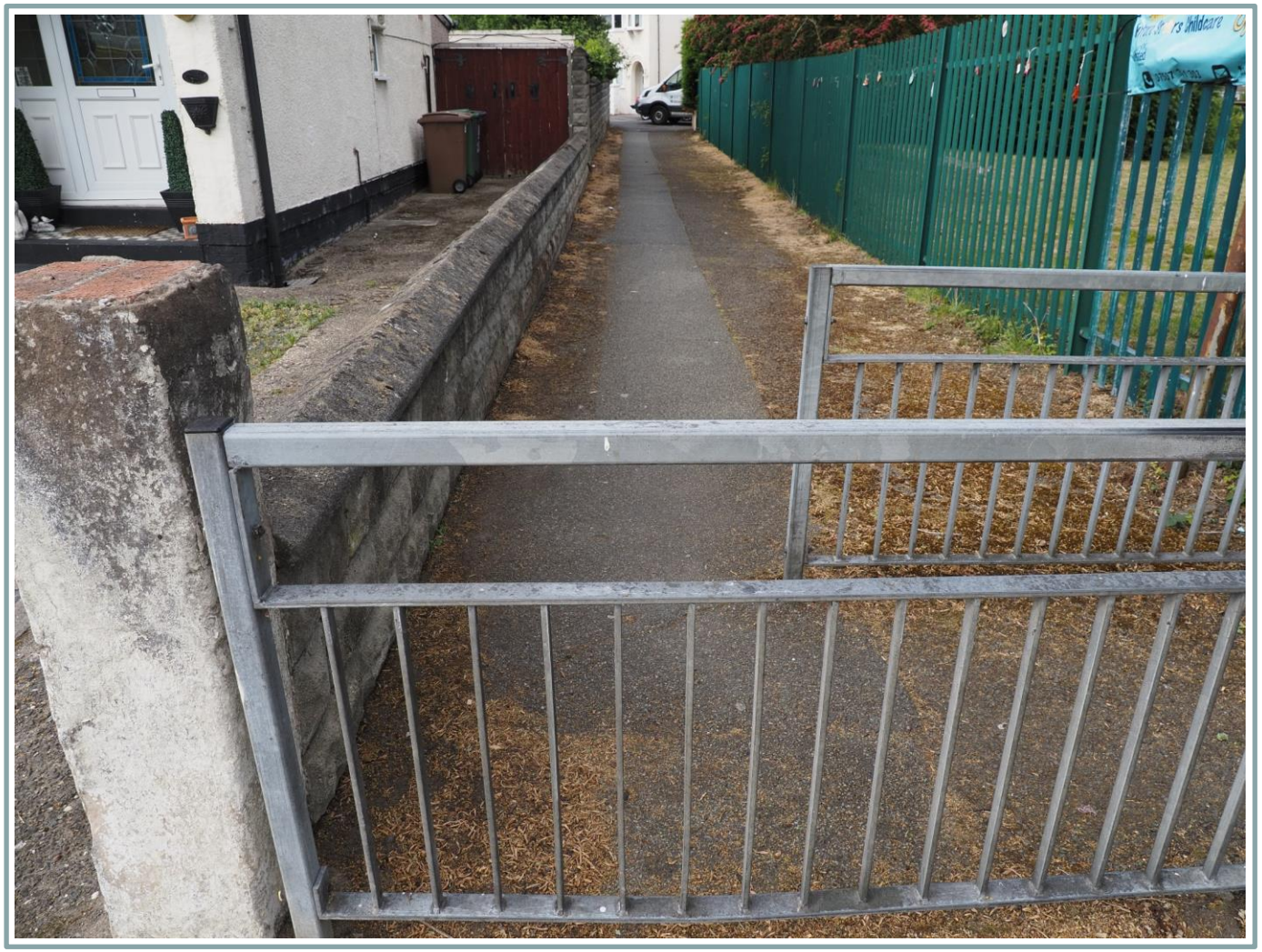

Location C

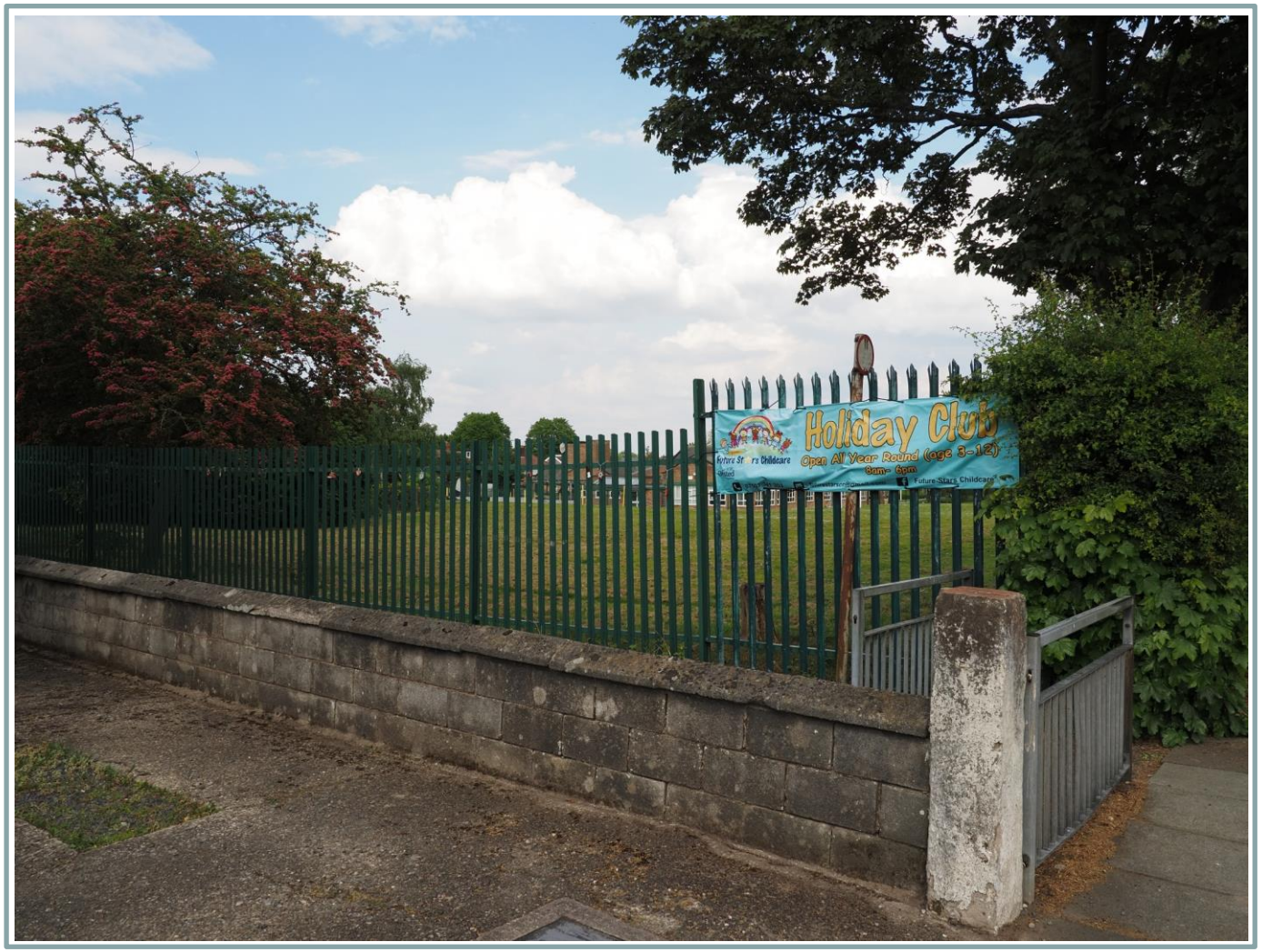

Location D

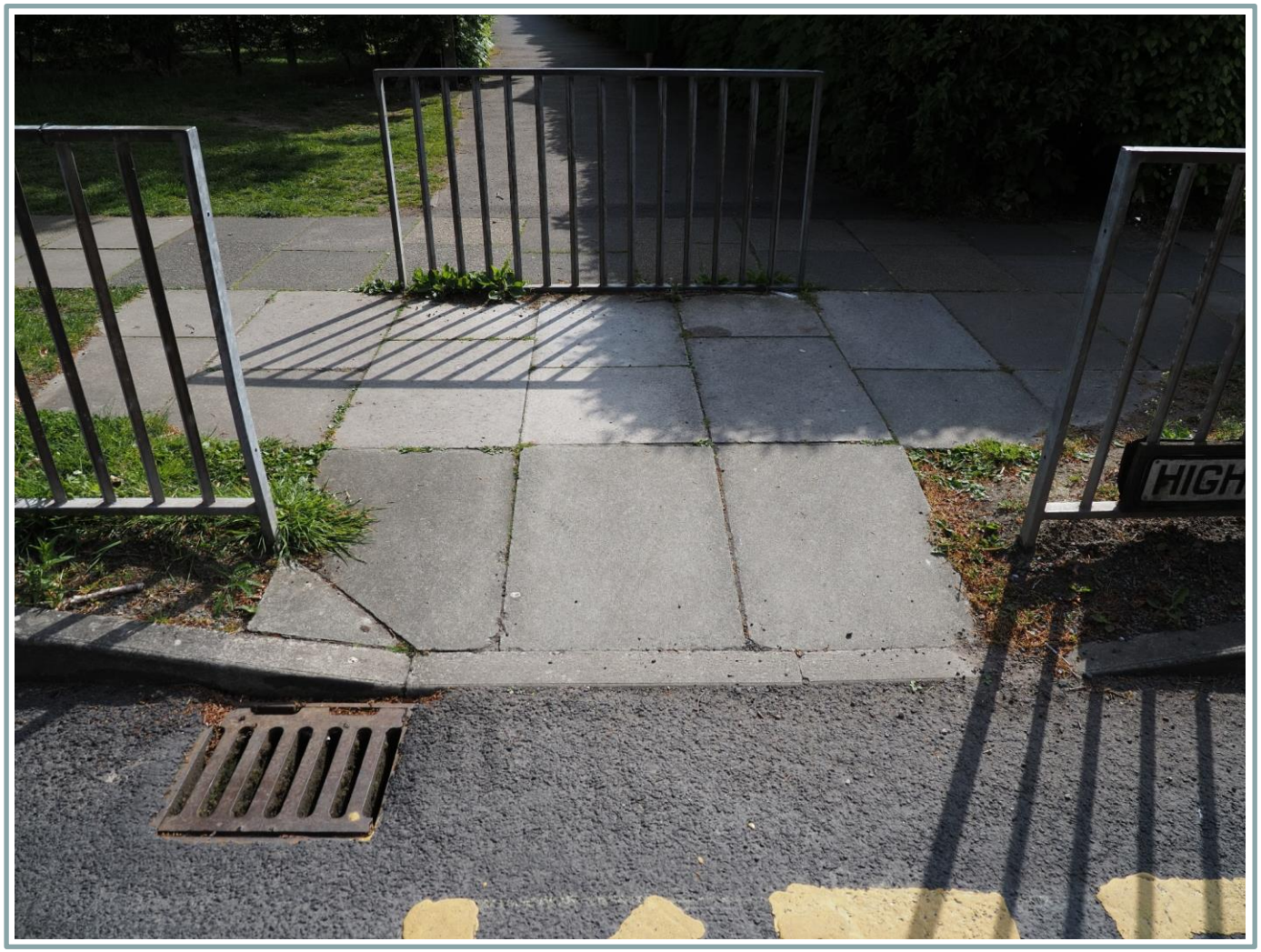

Location D

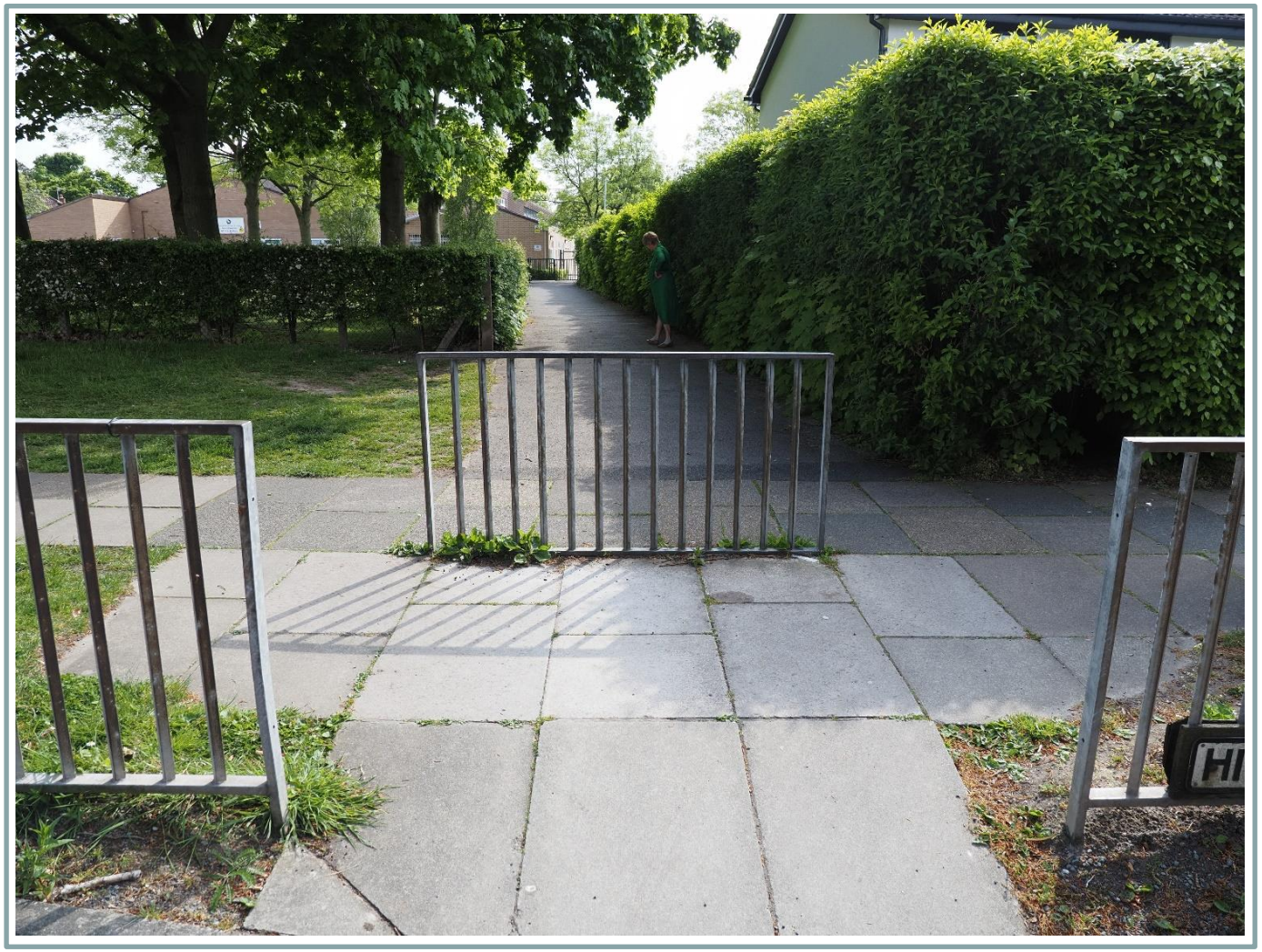

Location D

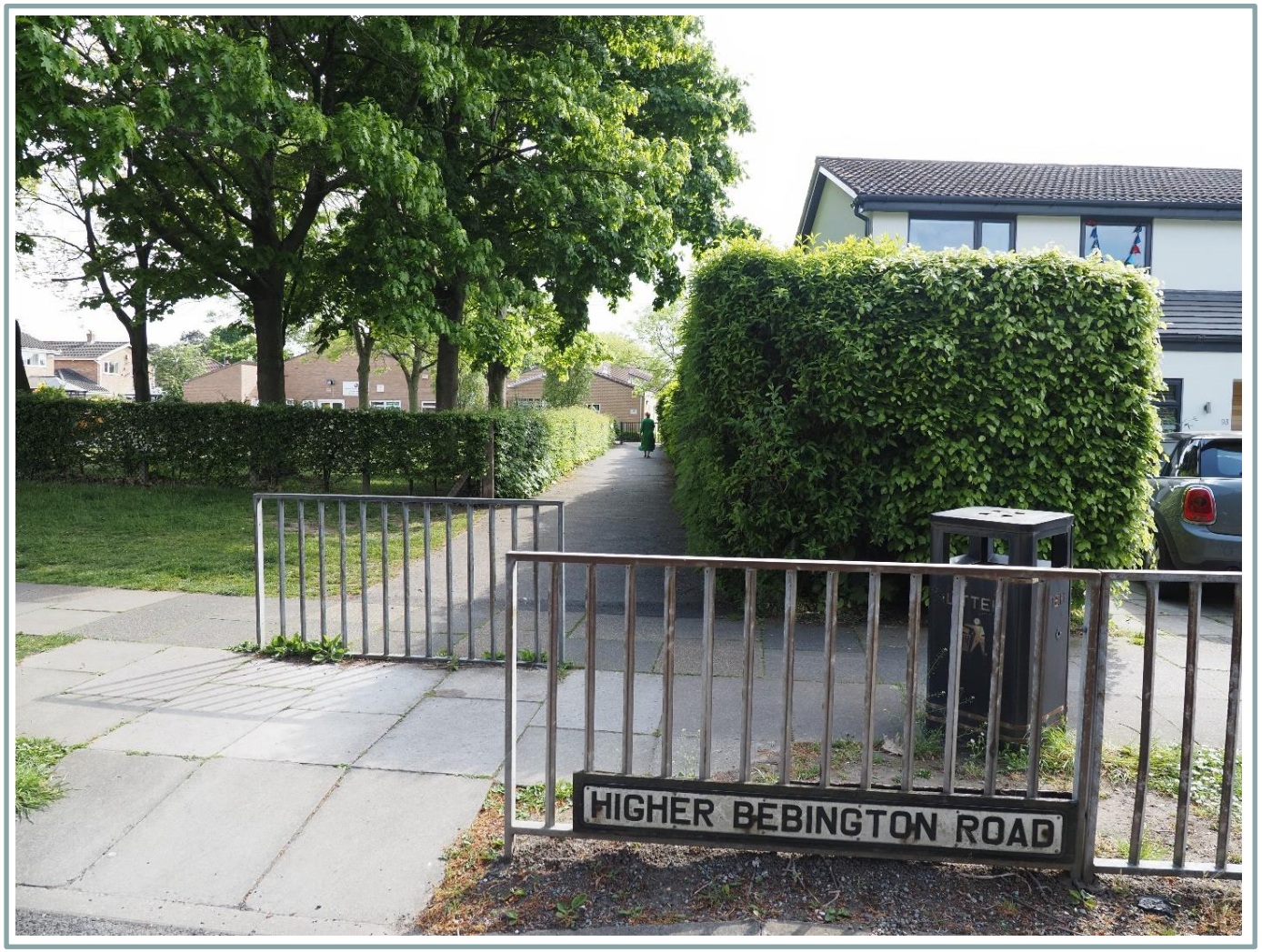

Location E

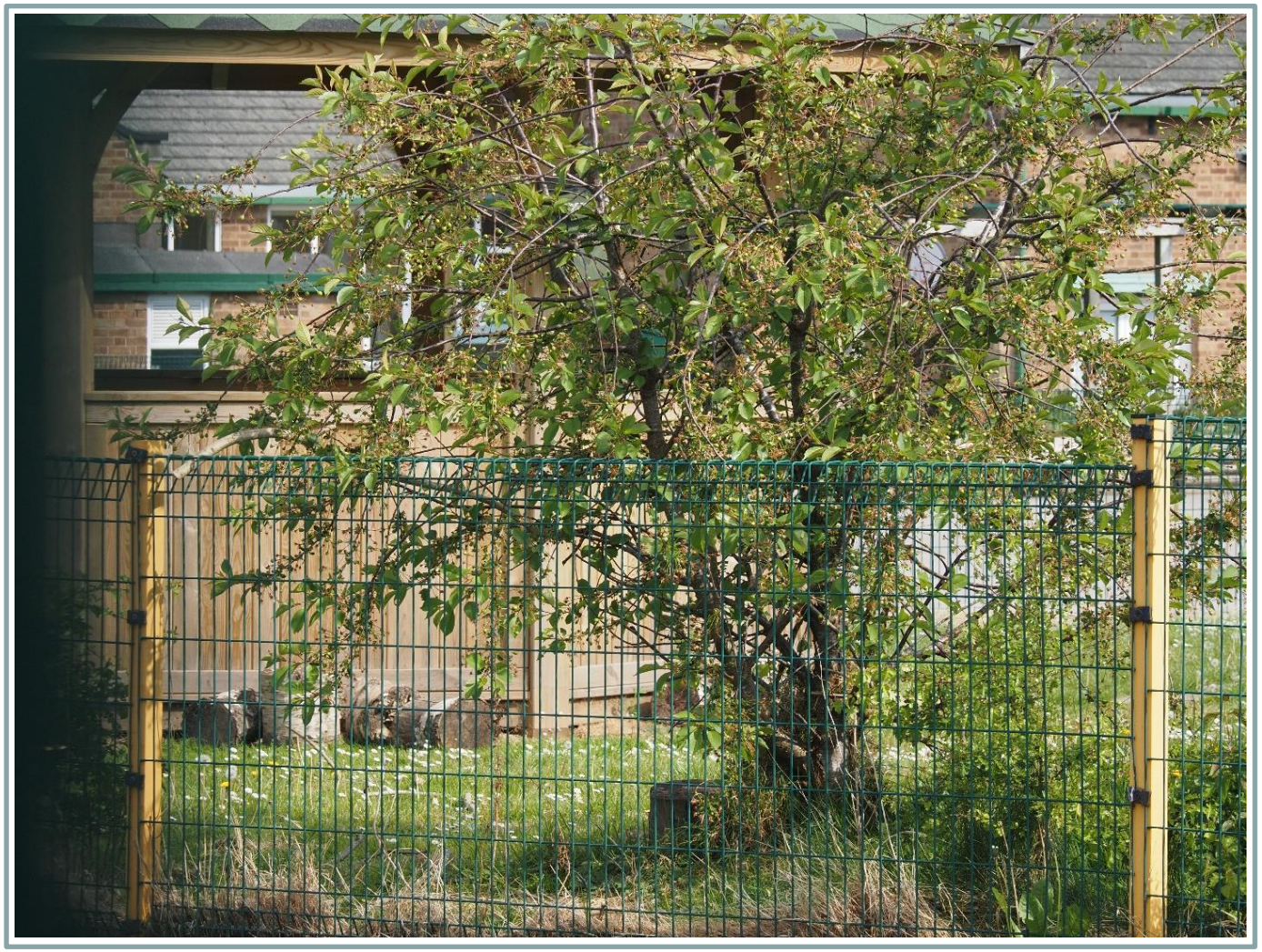

Location E

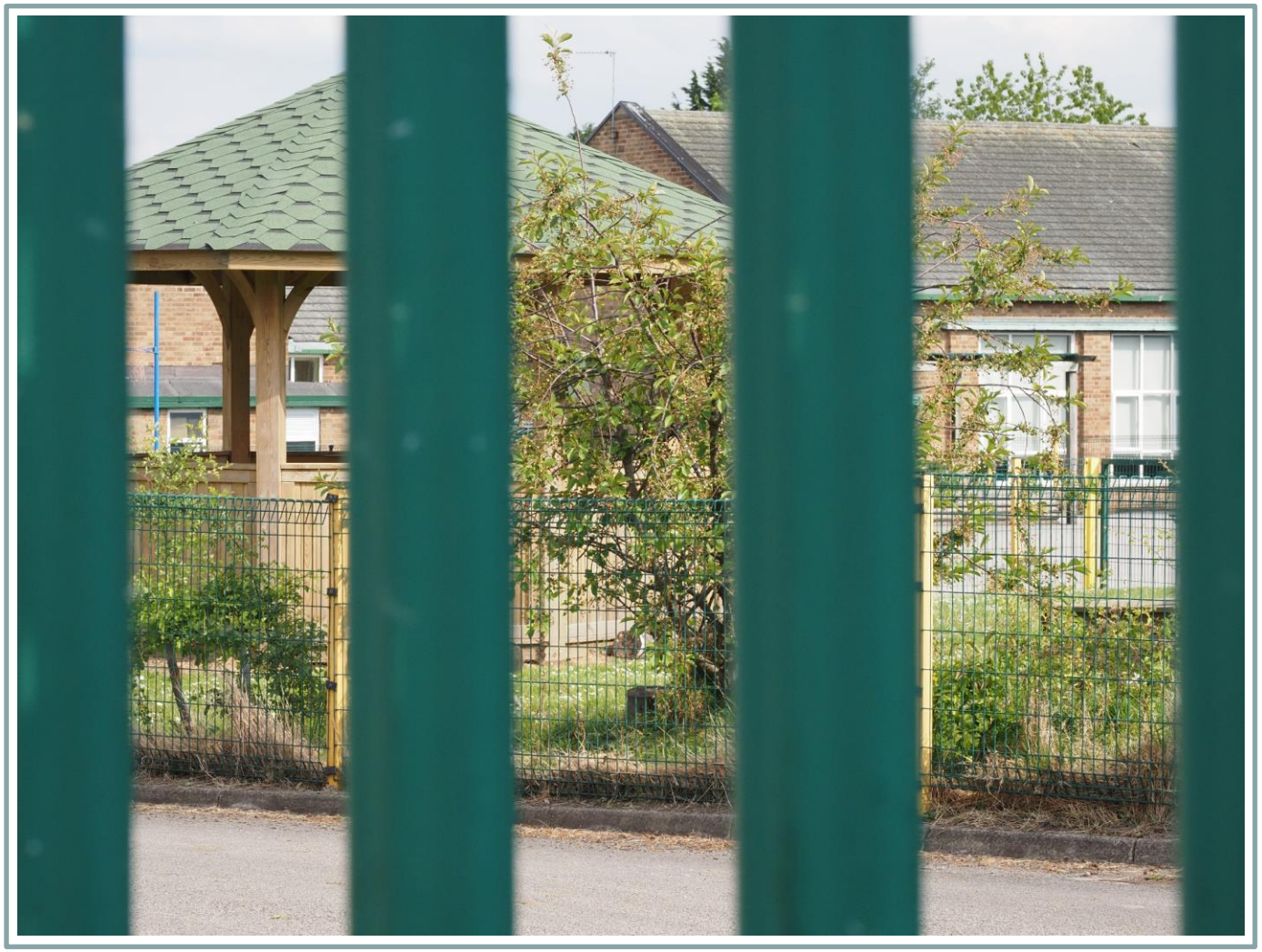

Location E

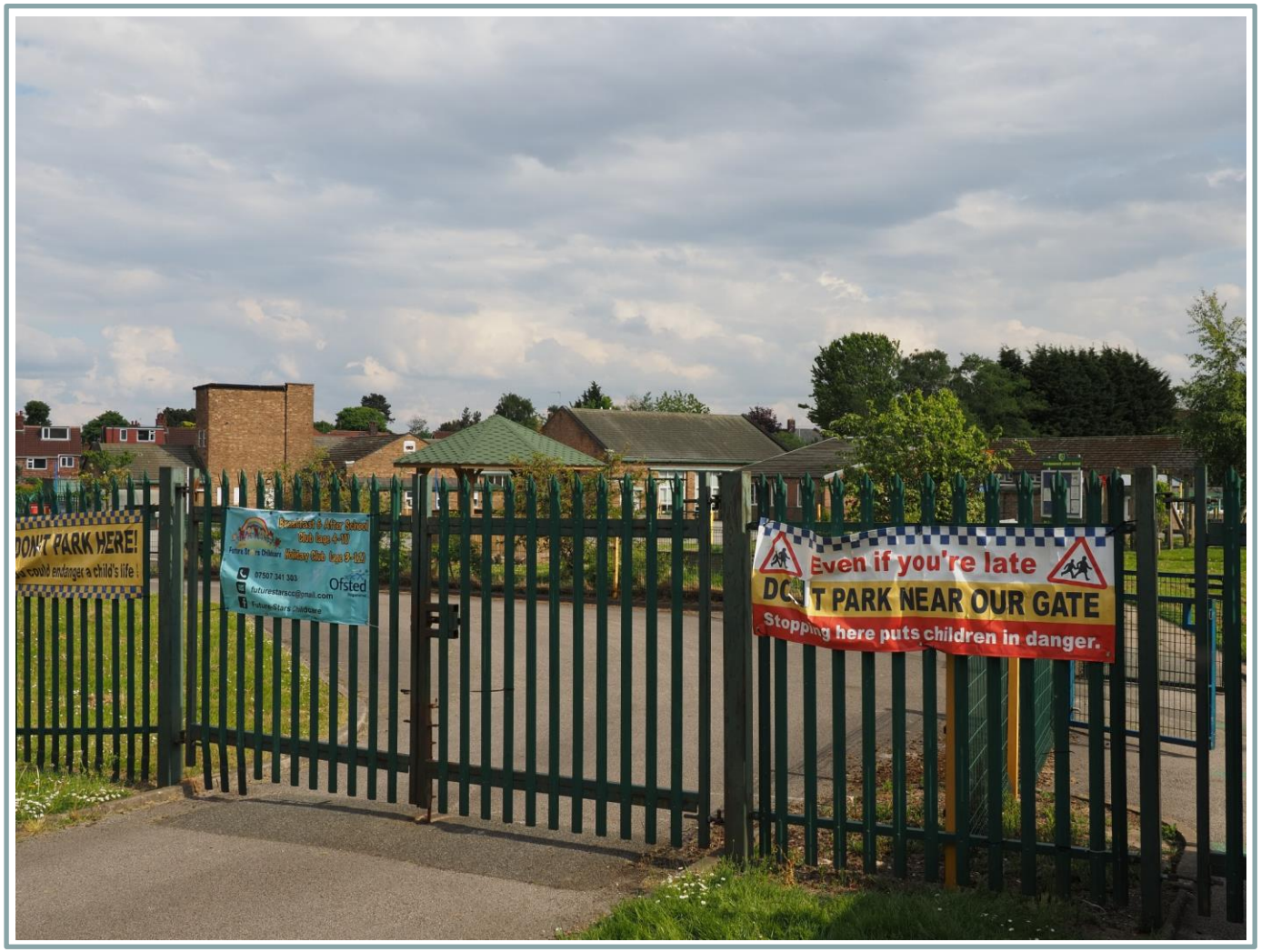
DON'T PARK HERE!
Breakfast & After School
Club Age 4-11
Holiday Club Age 3-11
07507 341 303
futurestarscc@gmail.com
Ofsted
Even if you're late
DO T PARK NEAR OUR GATE
Stopping here puts children in danger.

Location F

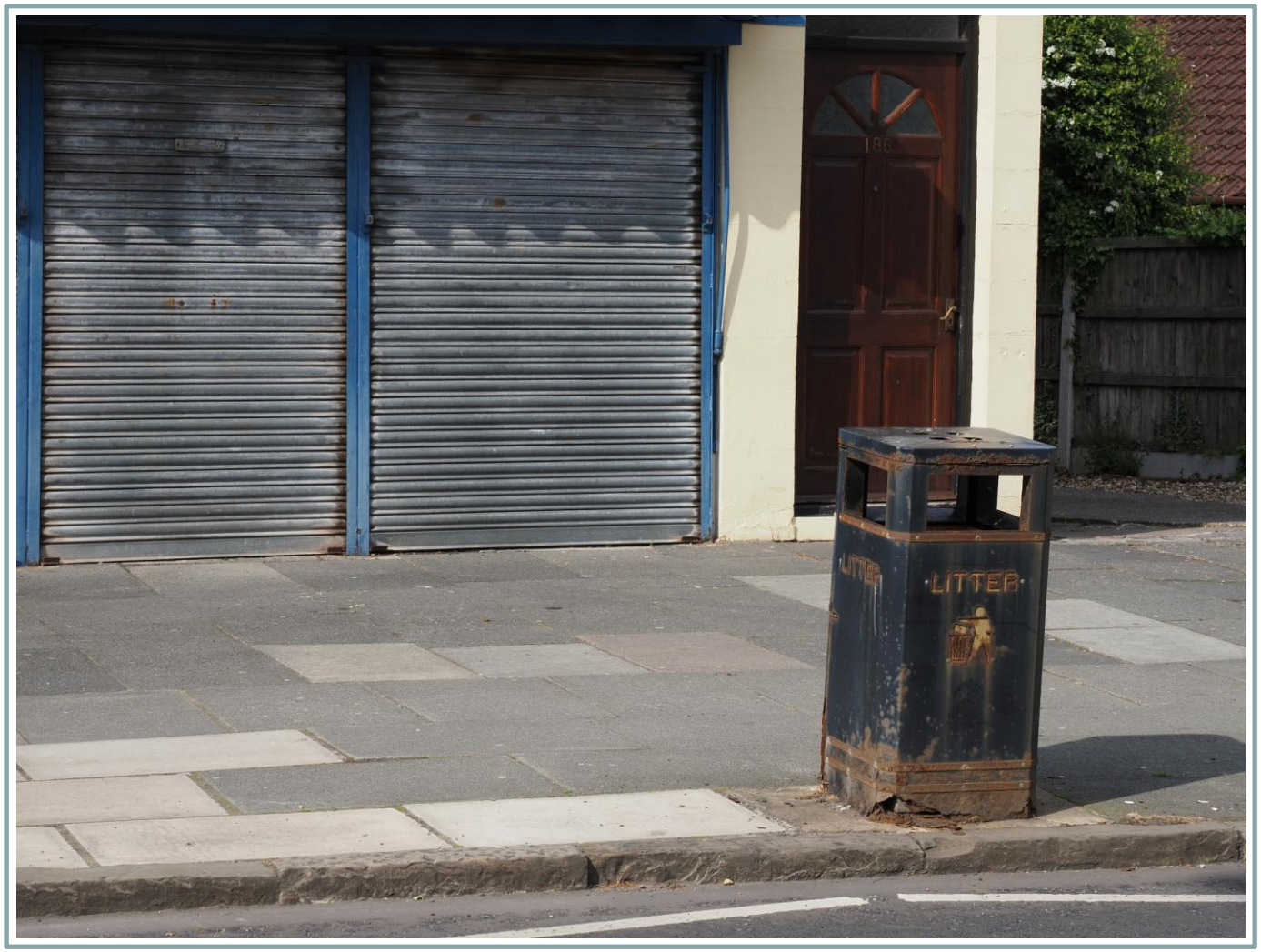

Location F

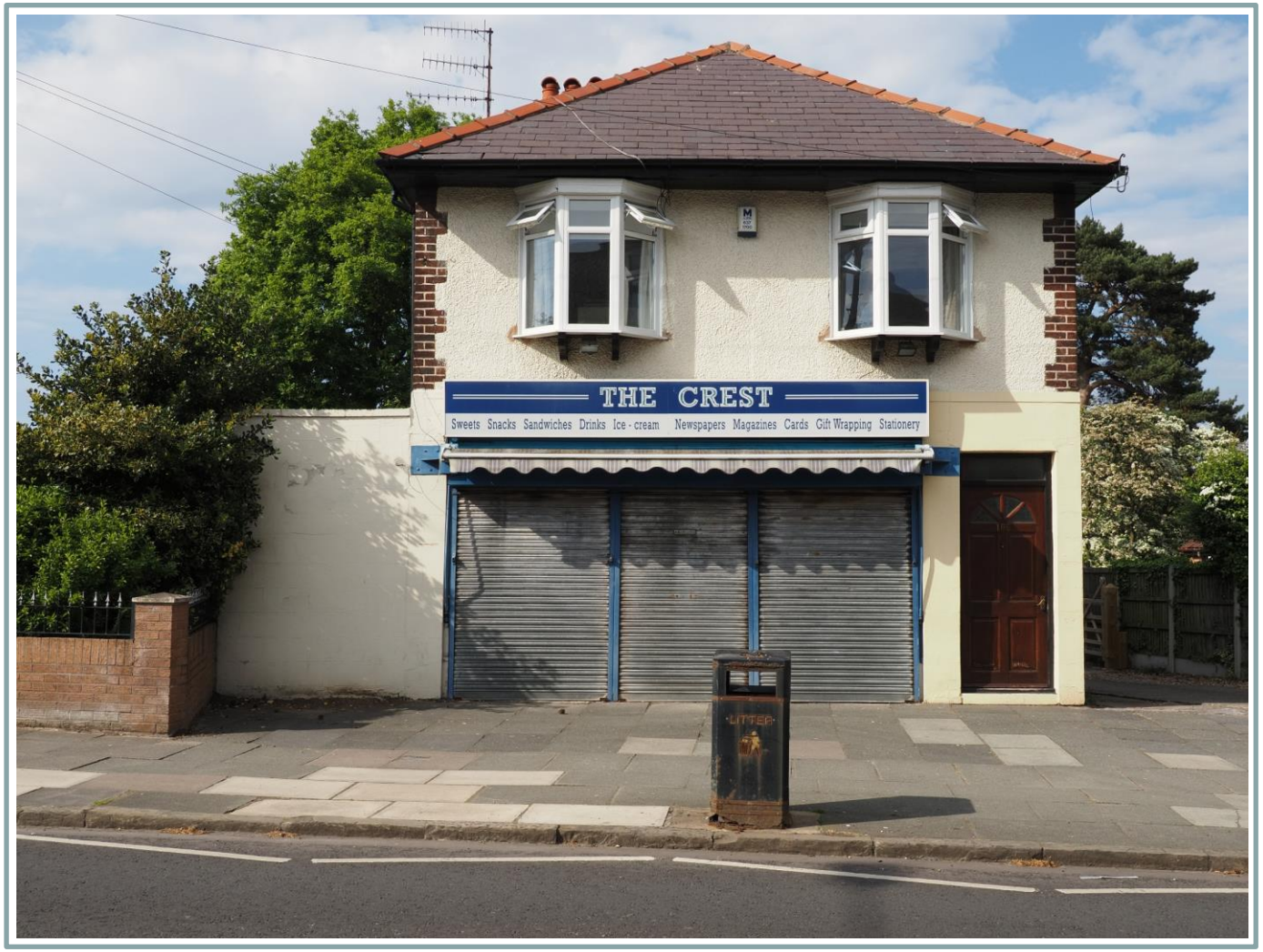
THE CREST
Sweets Snacks Sandwiches Drinks Ice - cream Newspapers Magazines Cards Gift Wrapping Stationery
LITTER

Location G

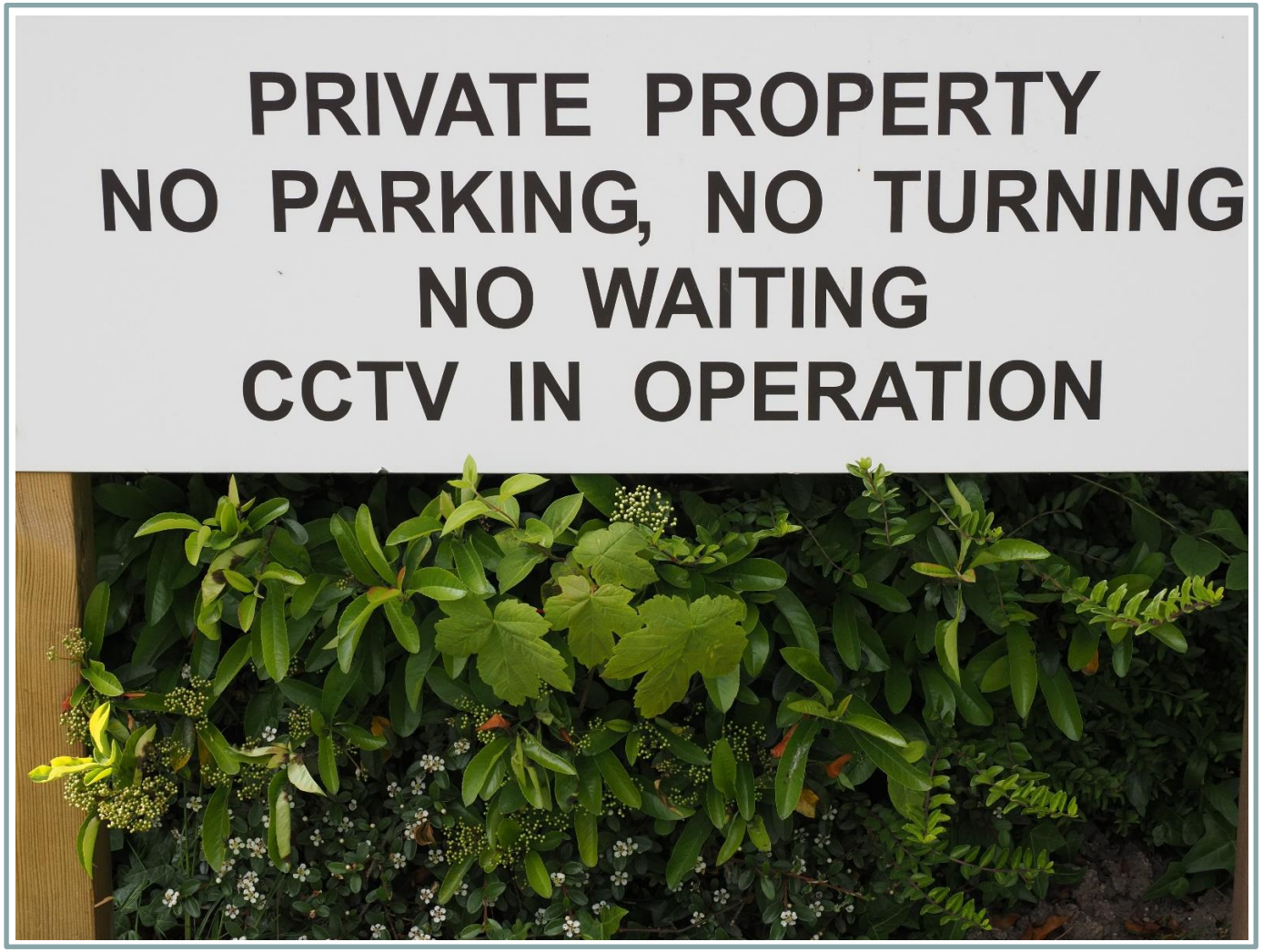
PRIVATE PROPERTY
NO PARKING, NO TURNING
NO WAITING
CCTV IN OPERATION

Location G

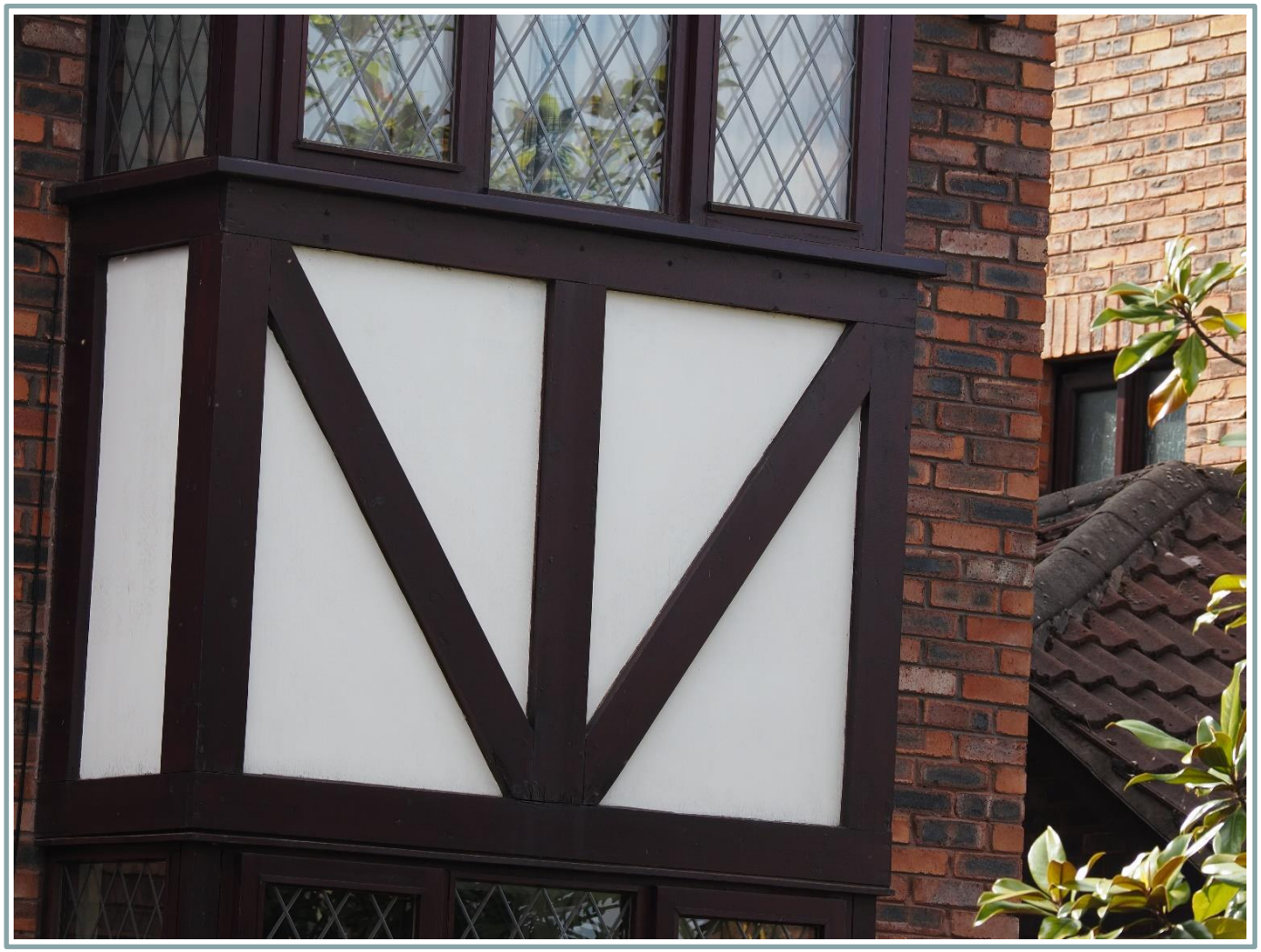

Location G

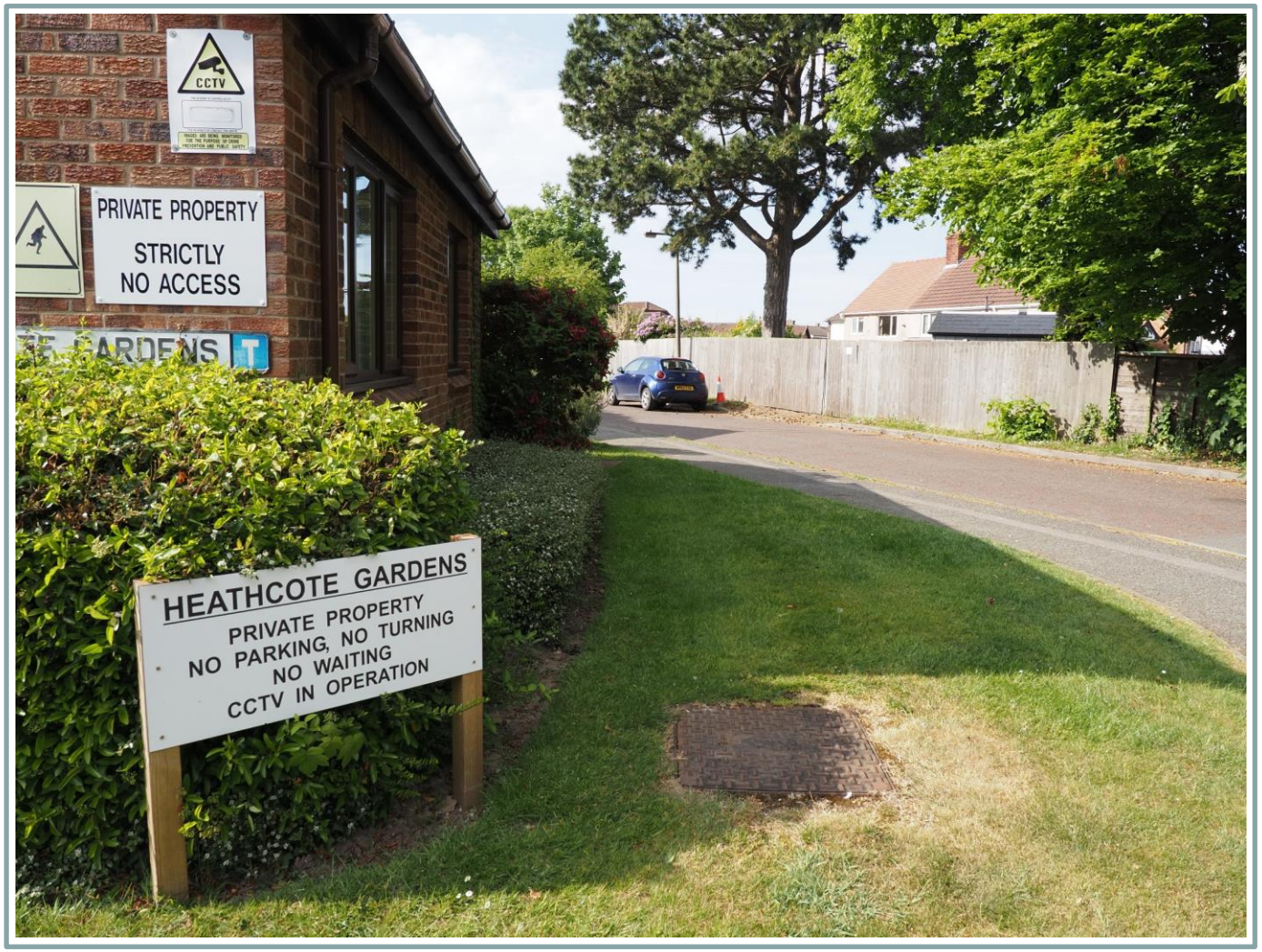
CCTV
PRIVATE PROPERTY
STRICTLY
NO ACCESS
HEATHCOTE GARDENS
PRIVATE PROPERTY
NO PARKING, NO TURNING
NO WAITING
CCTV IN OPERATION

Location H

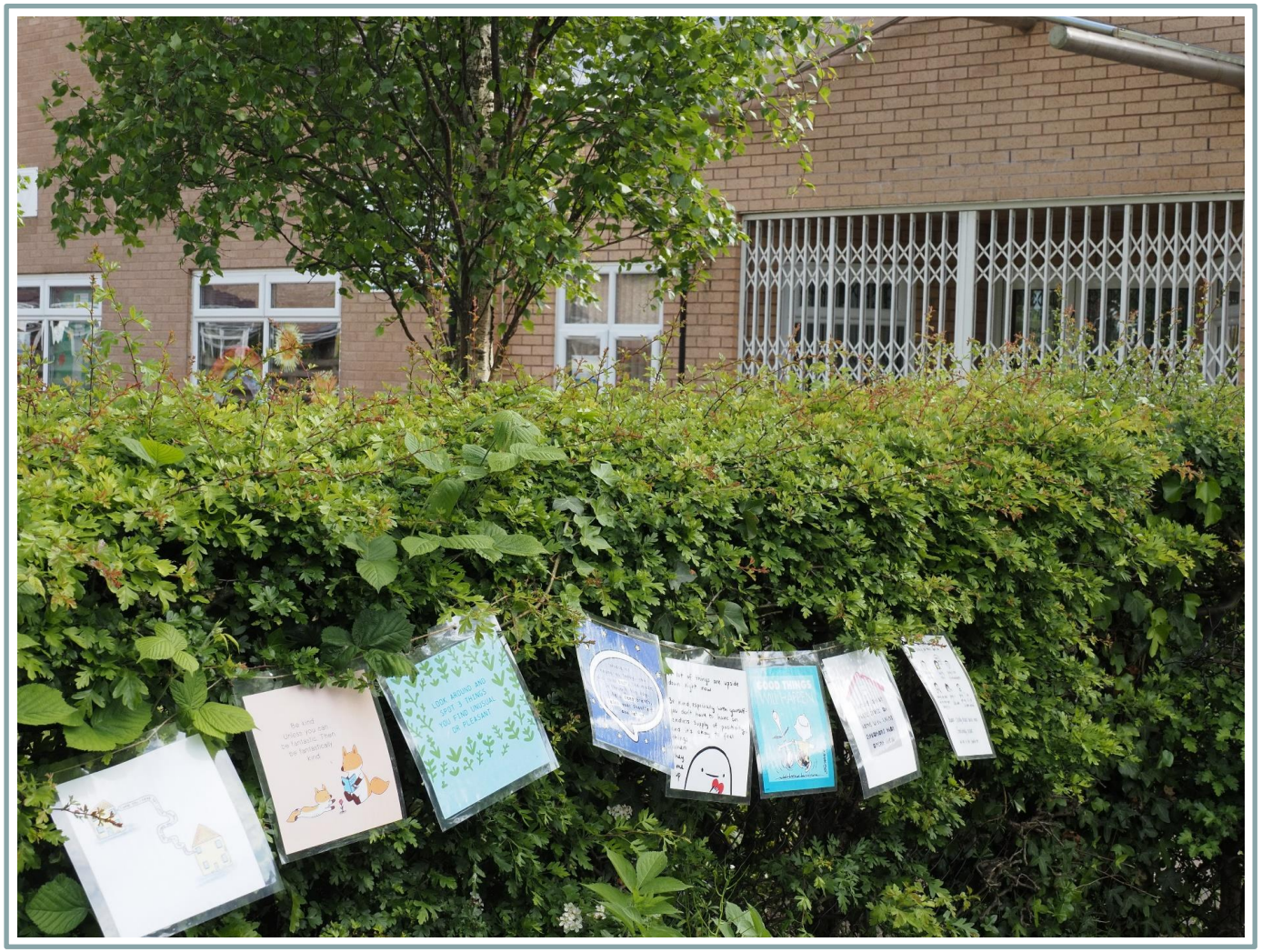
LOOK AROUND AND SPOT 5 THINGS YOU FIND UNUSUAL OR PLEASANT
GOOD THINGS

Location H

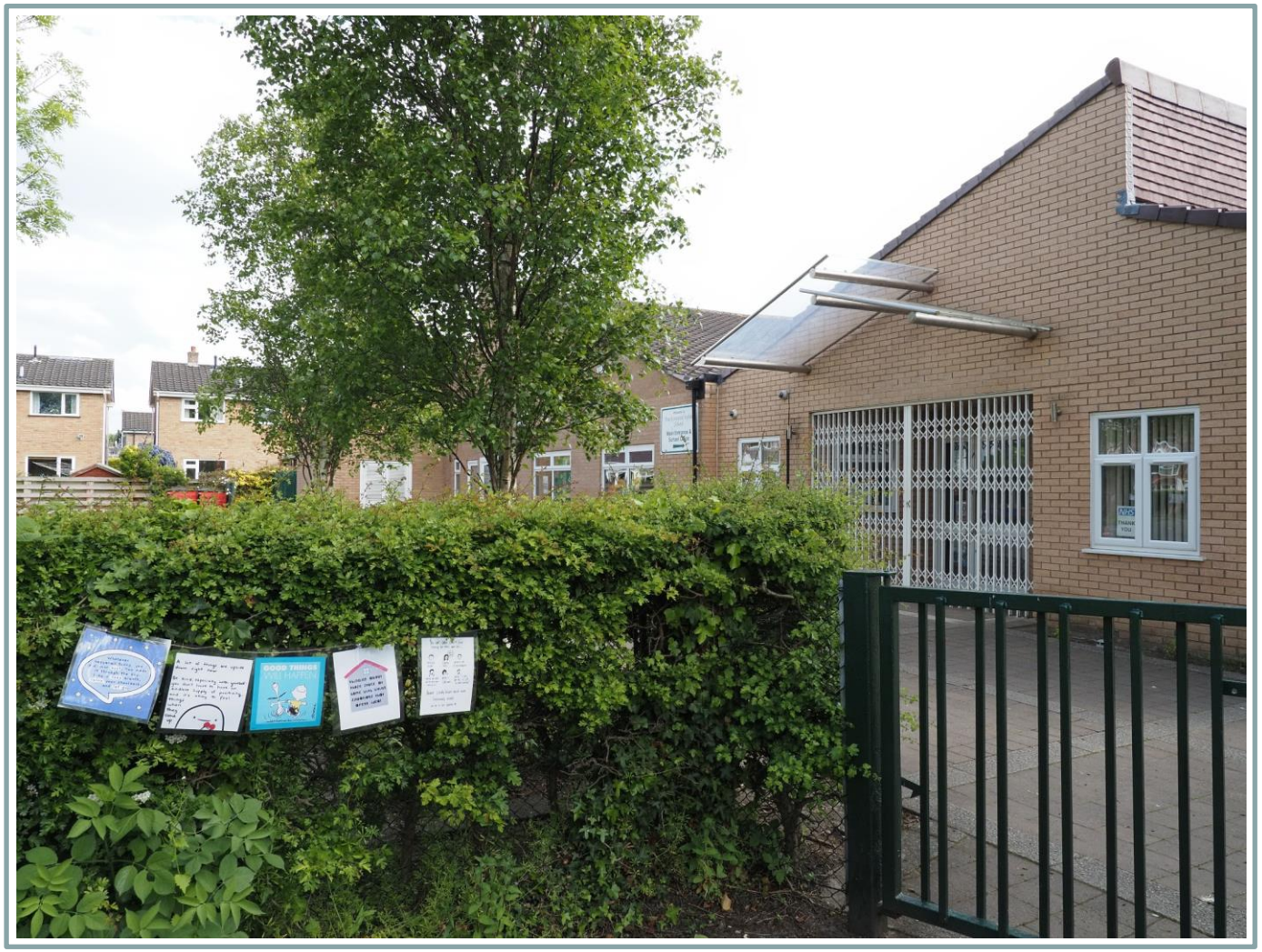

Location I

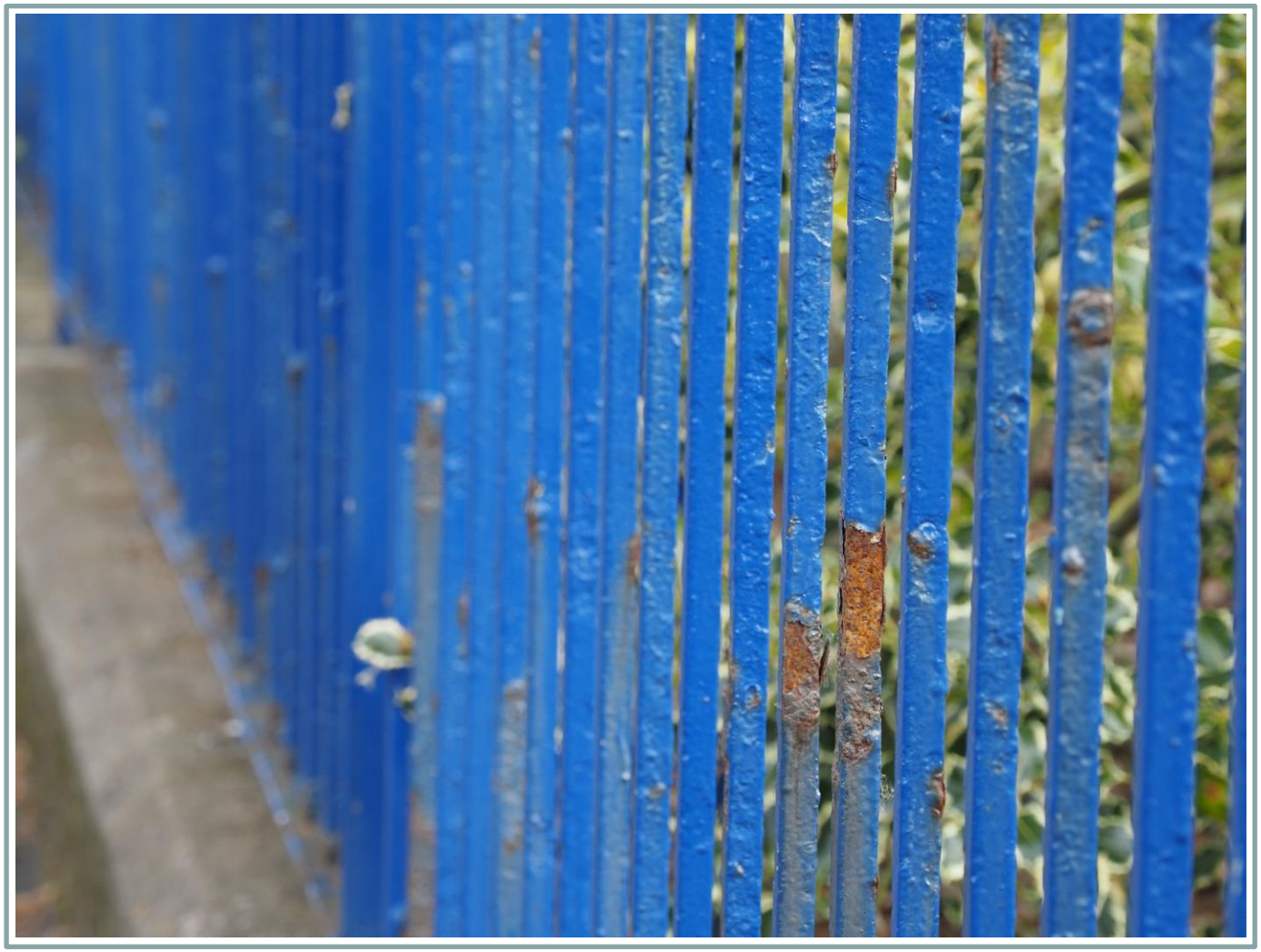

Location I

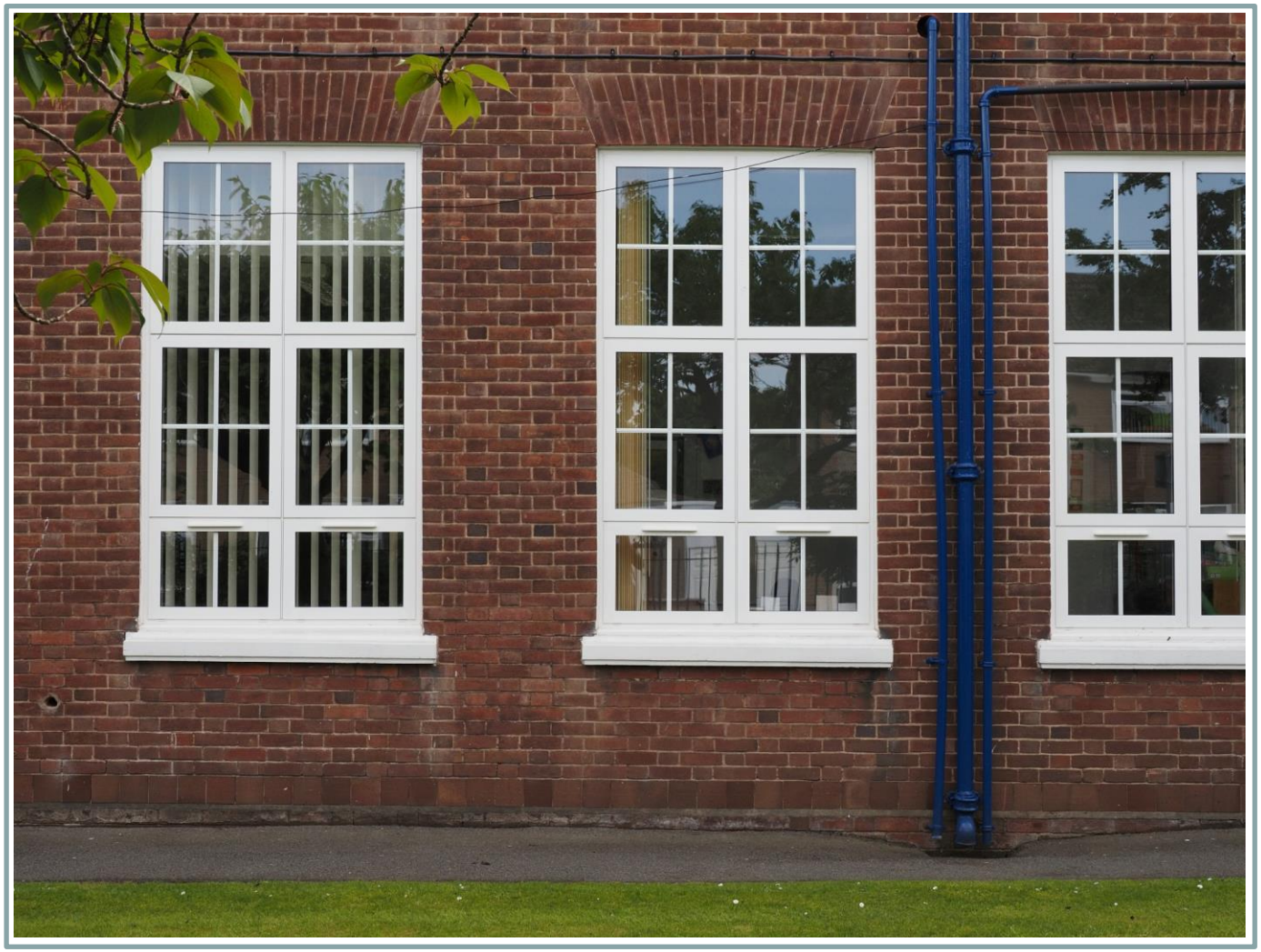

Location I

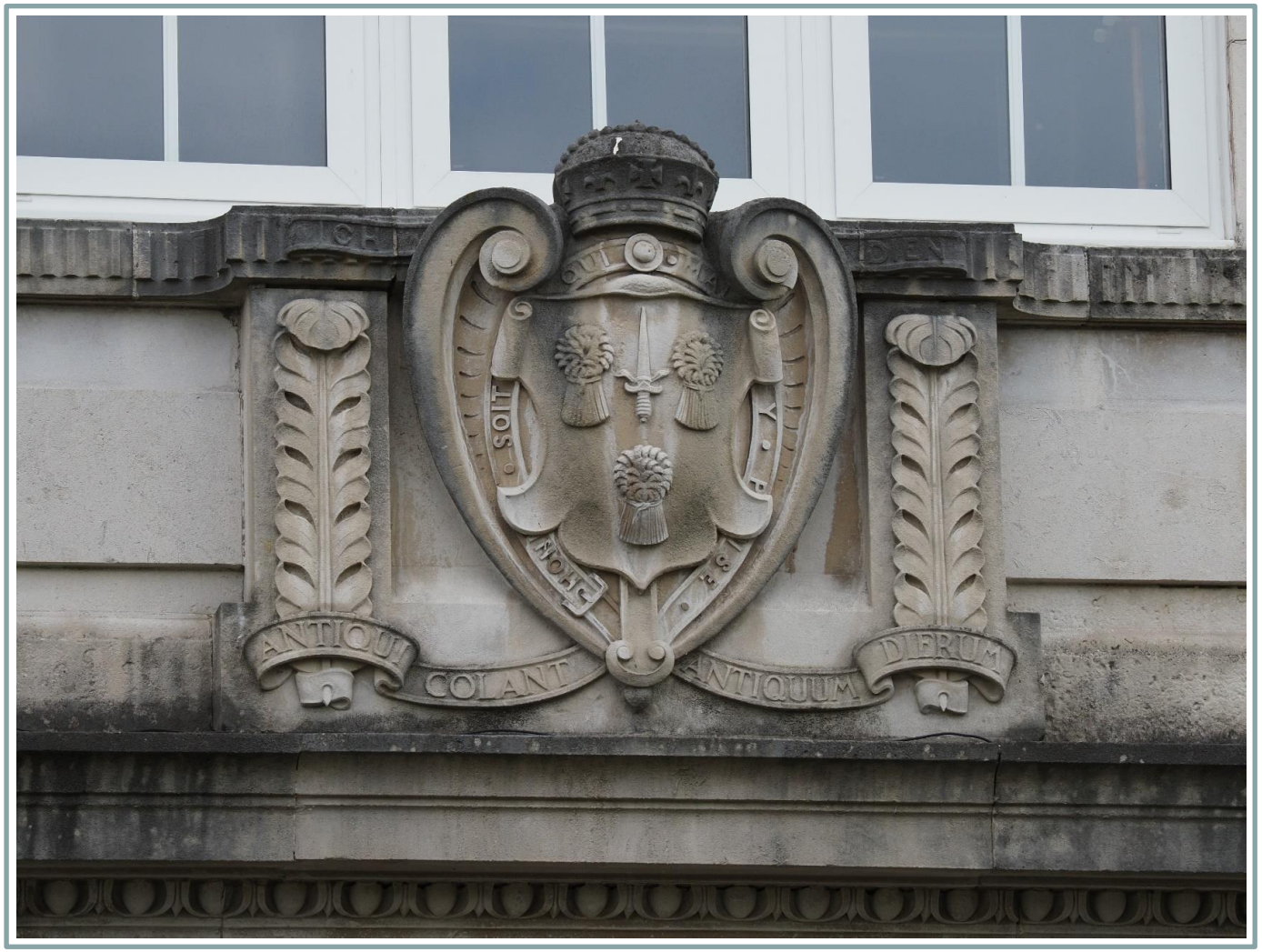

Location I

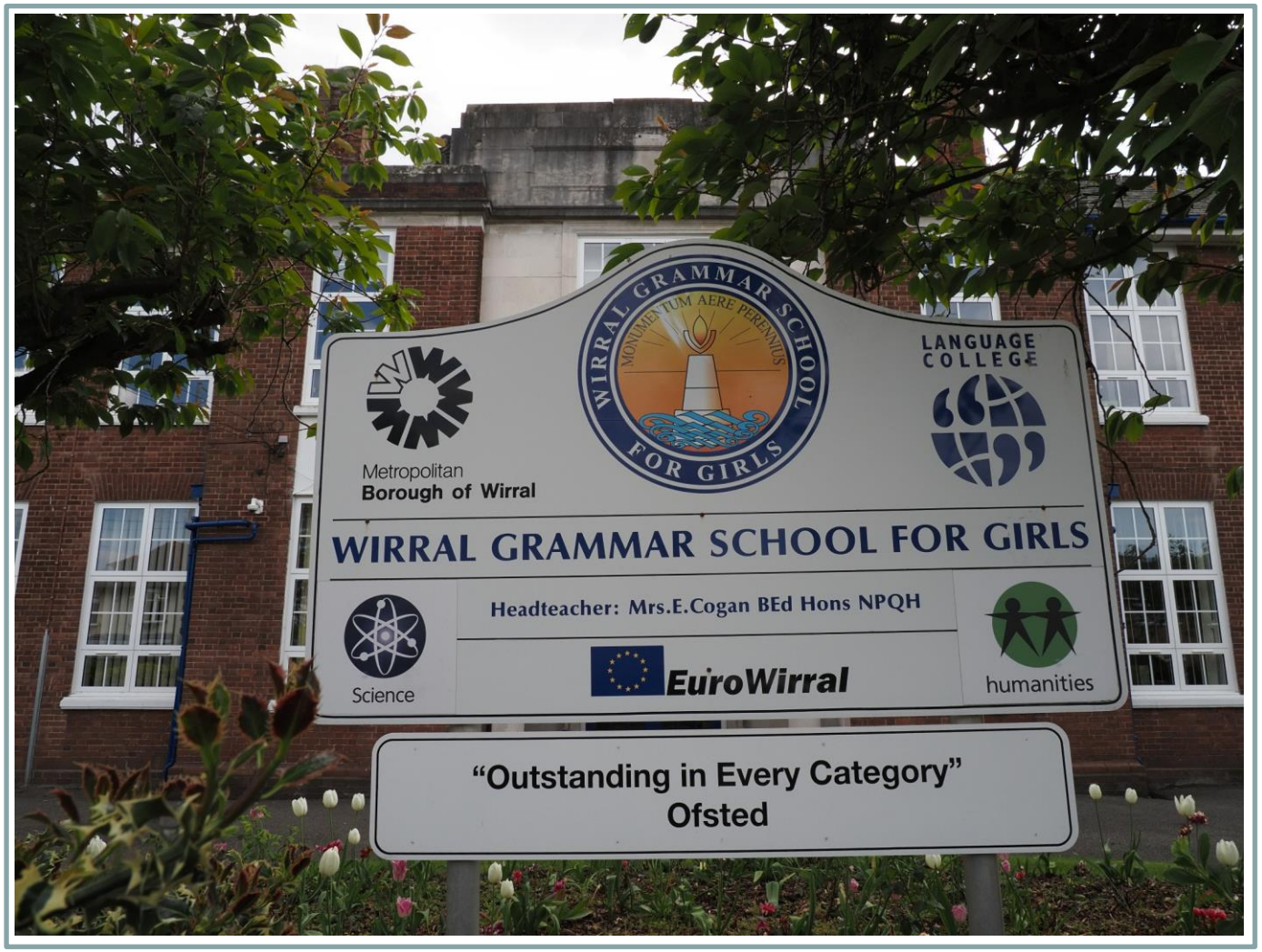
WIRRAL GRAMMAR SCHOOL FOR GIRLS
MOVIMENTUM AERE PERENNIUS
LANGUAGE COLLEGE
Metropolitan
Borough of Wirral
WIRRAL GRAMMAR SCHOOL FOR GIRLS
Headteacher: Mrs.E.Cogan BEd Hons NPQH
Science
EuroWirral
humanities
"Outstanding in Every Category"
Ofsted

Location J

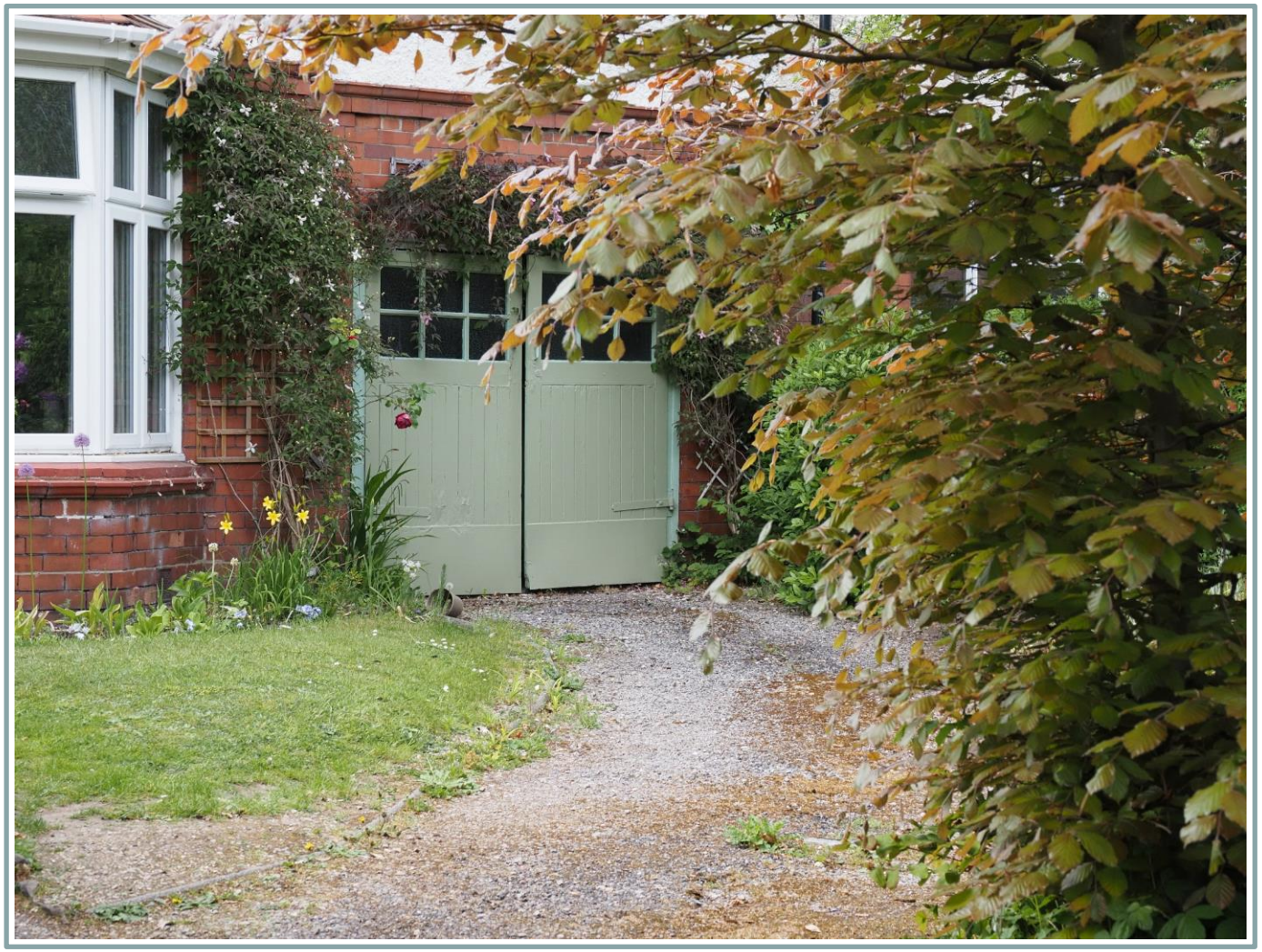

Location J

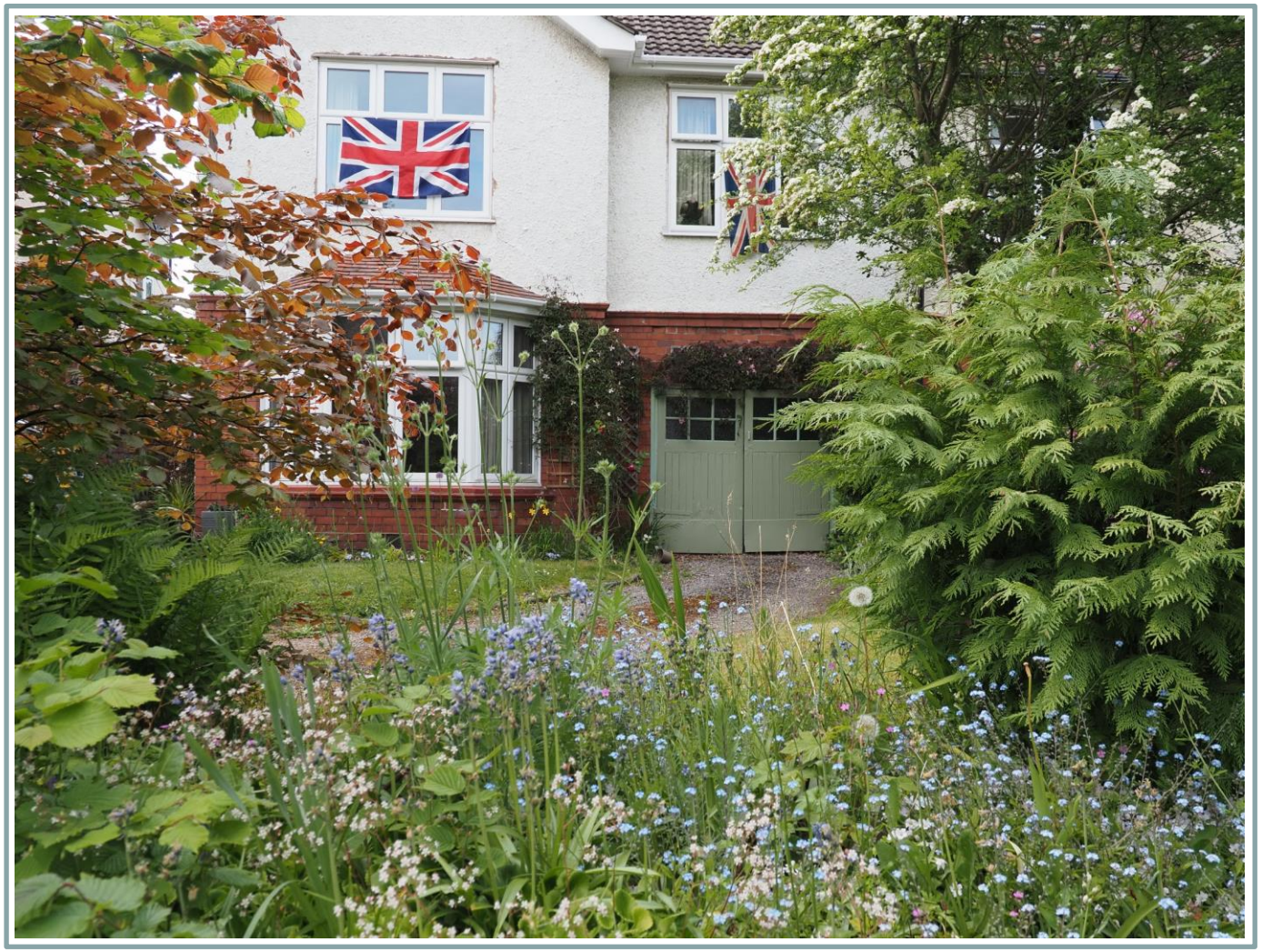

Location K

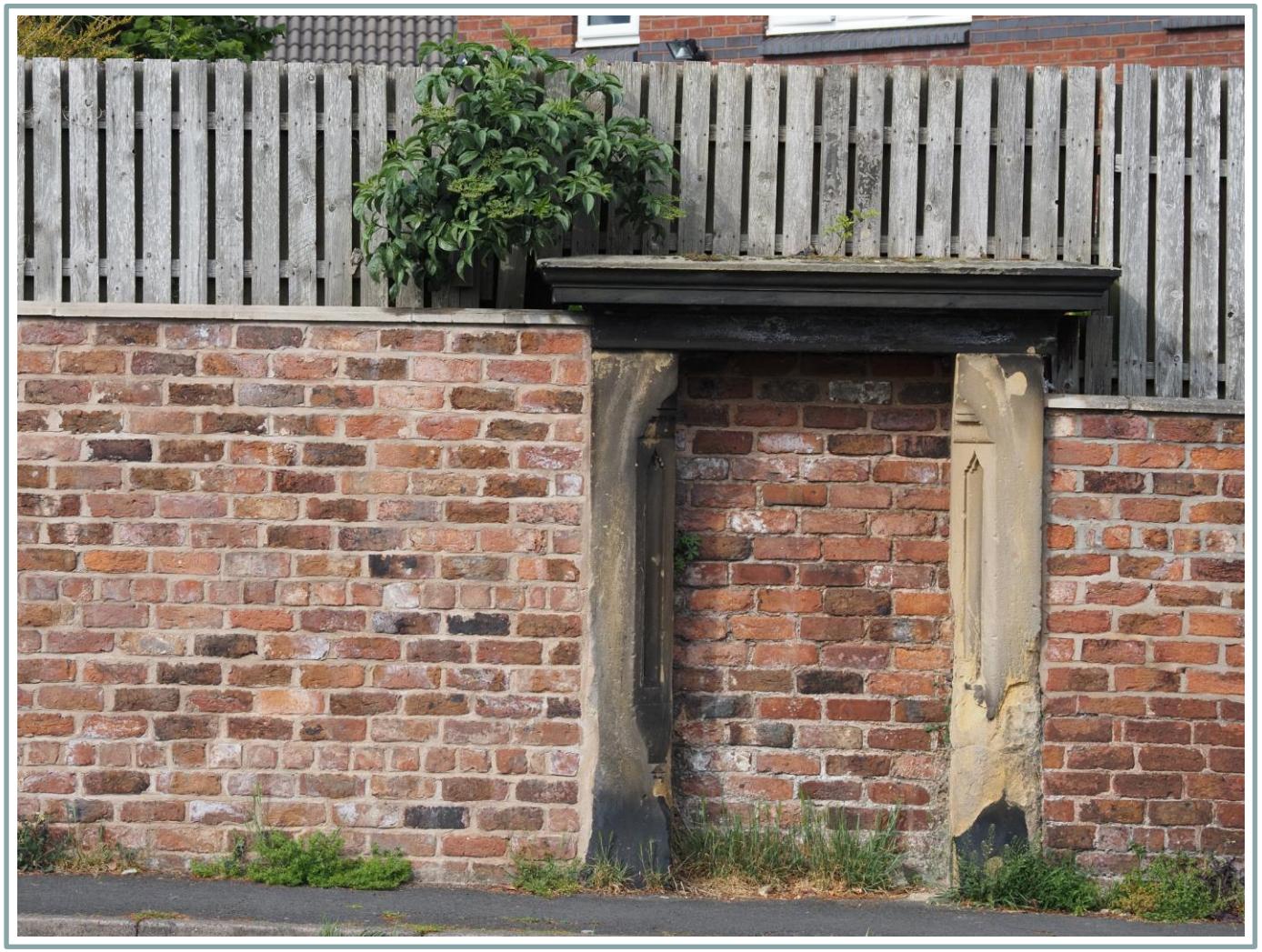

Location K

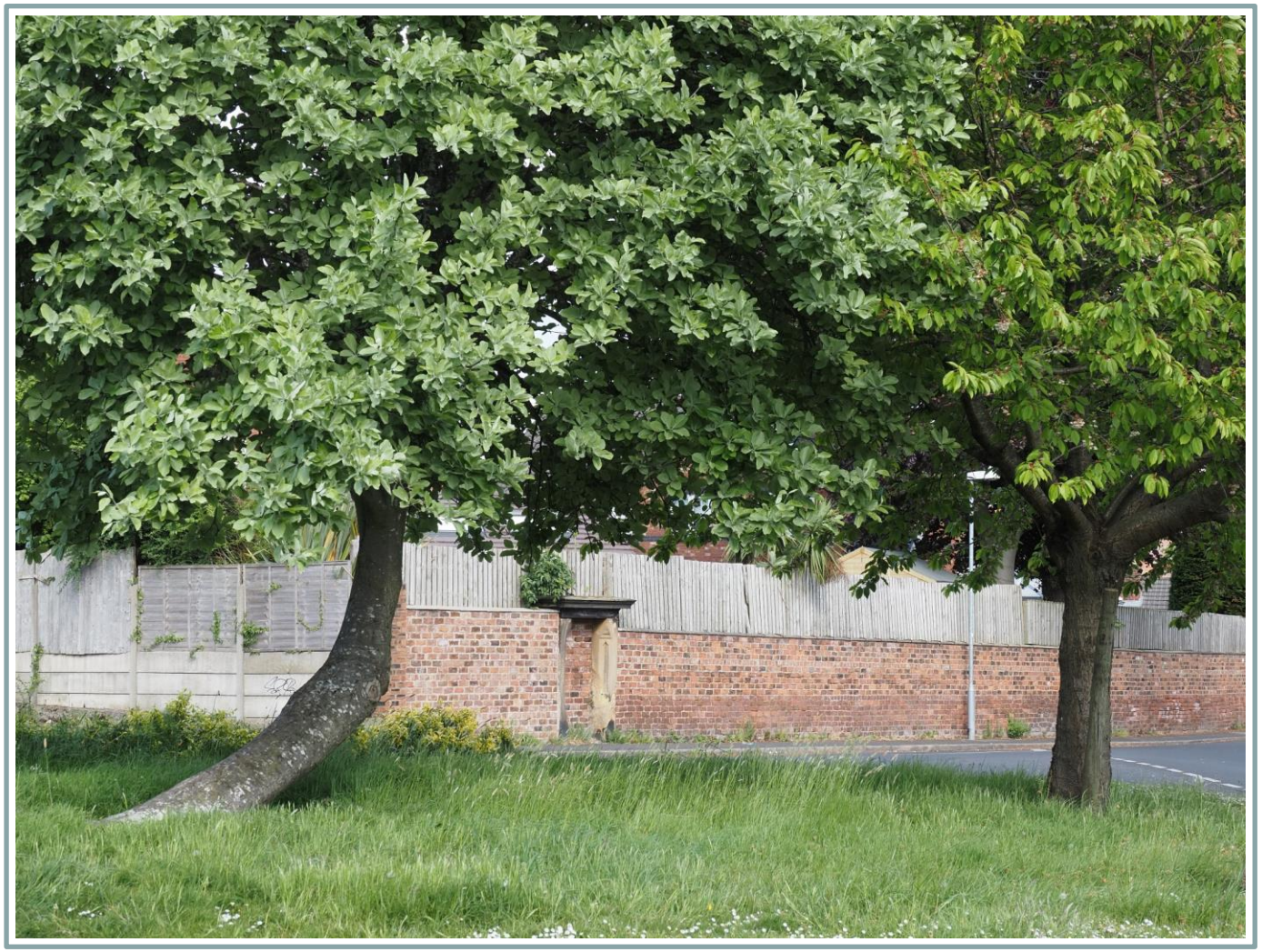

Location L

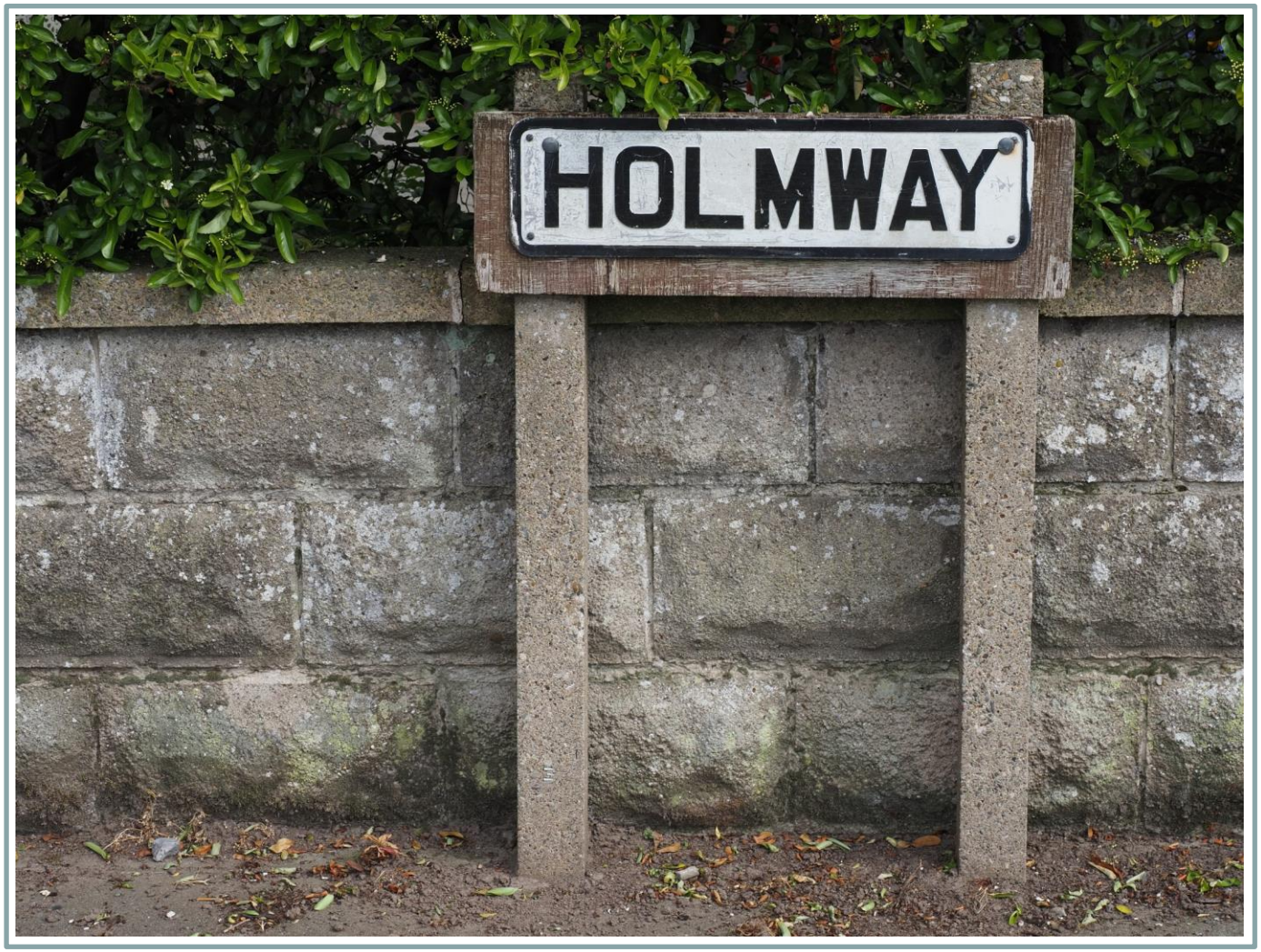

Location L

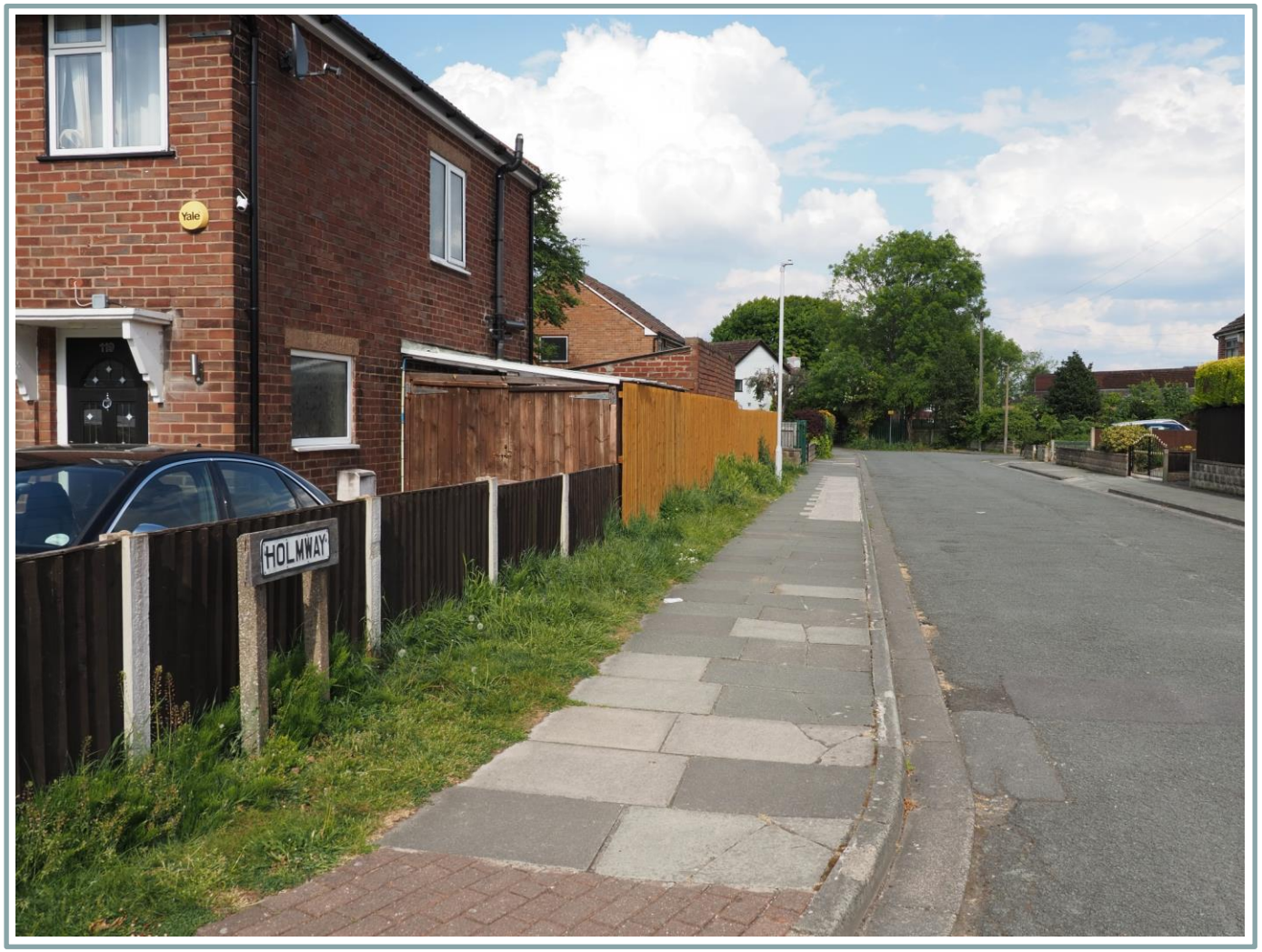

Location M

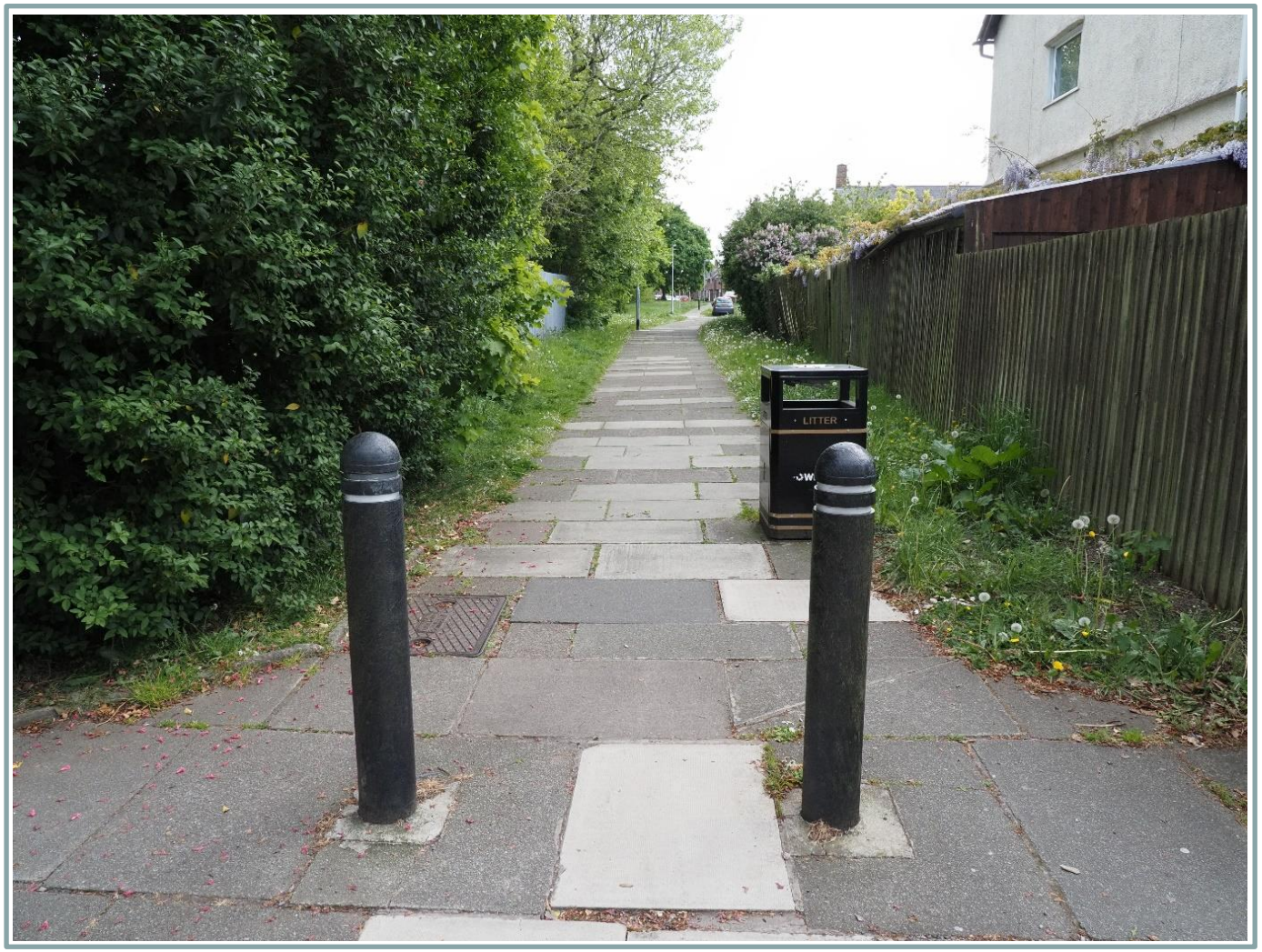

Location M

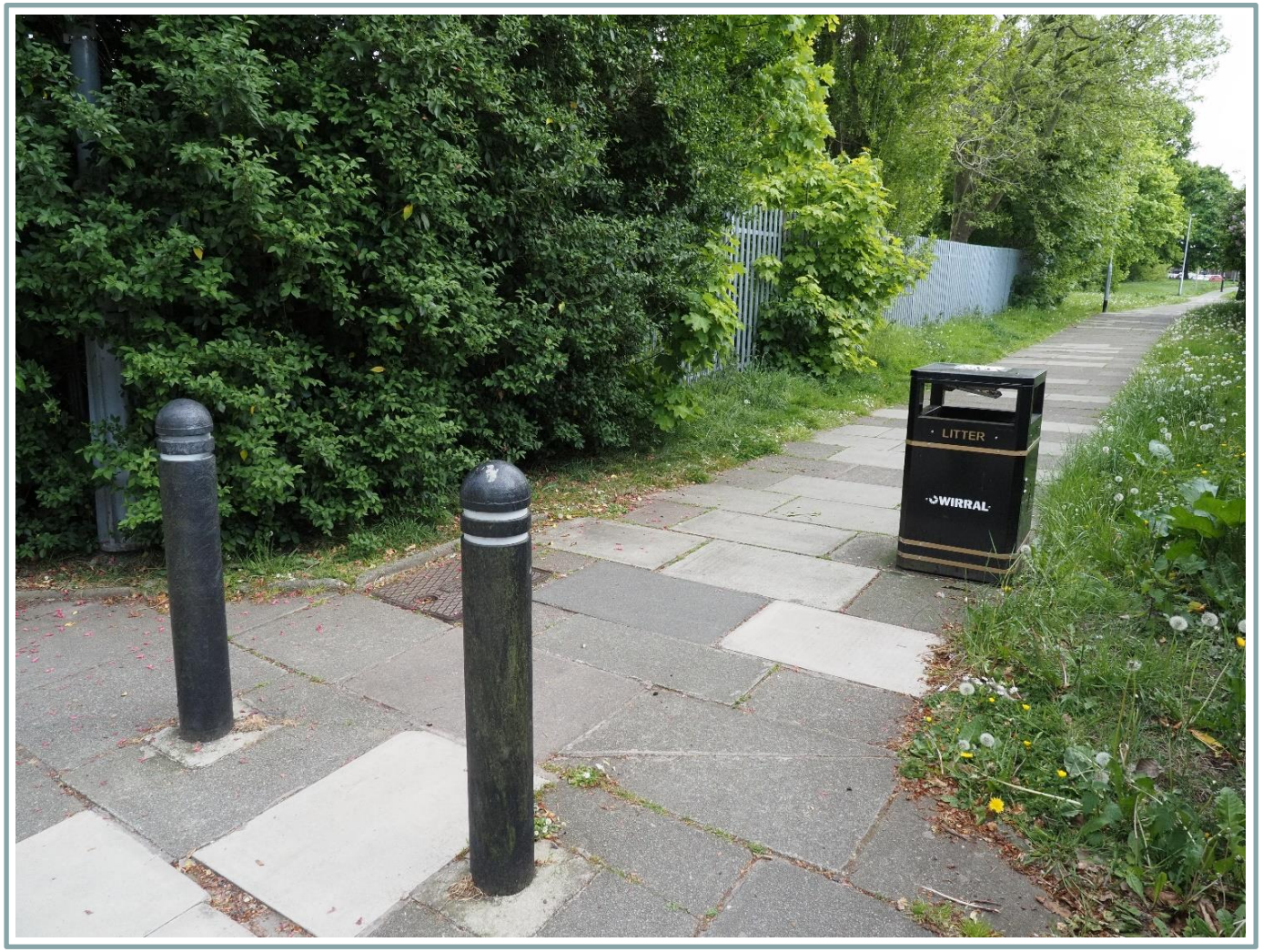

Location M

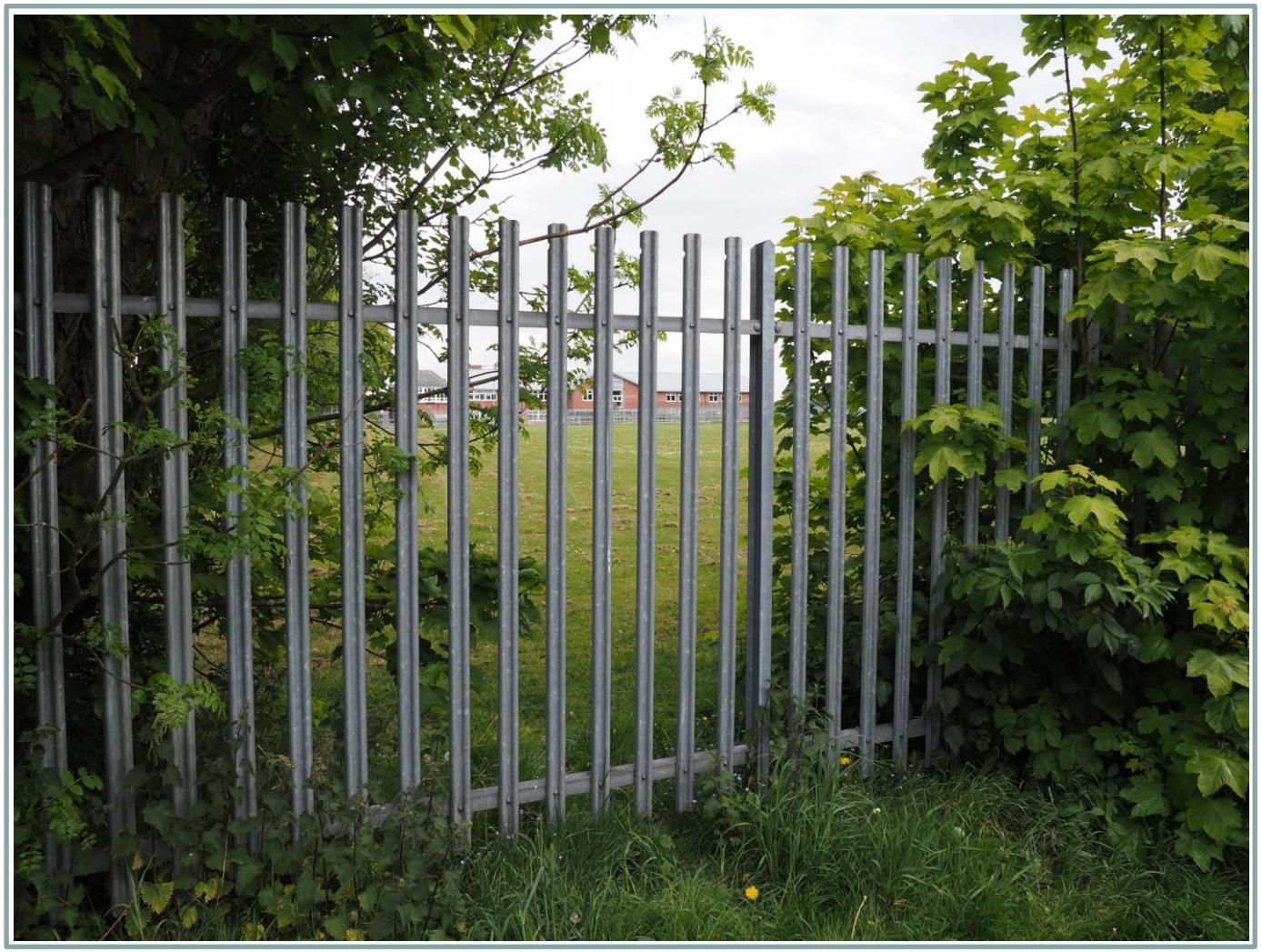

Location N

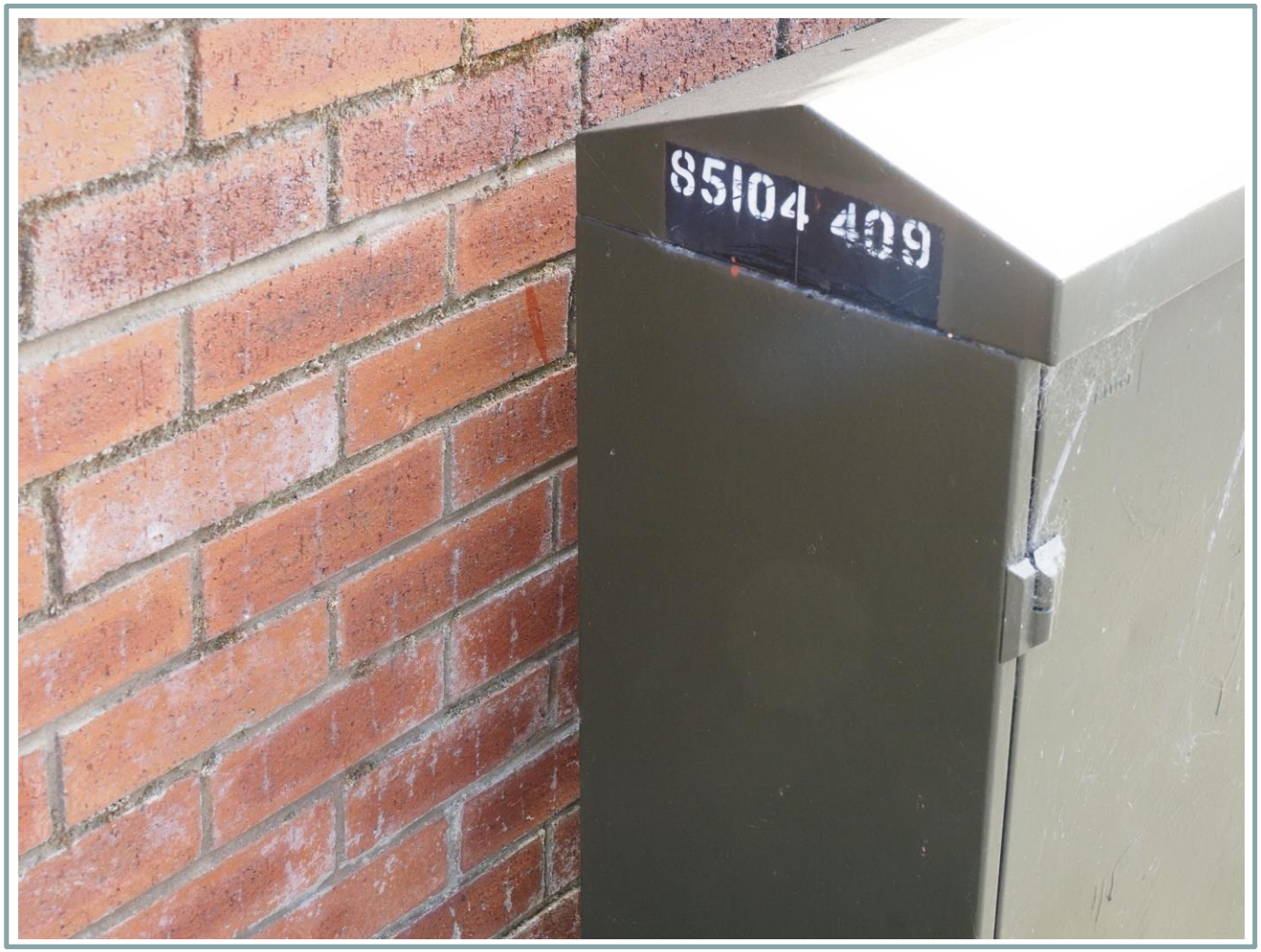

Location N

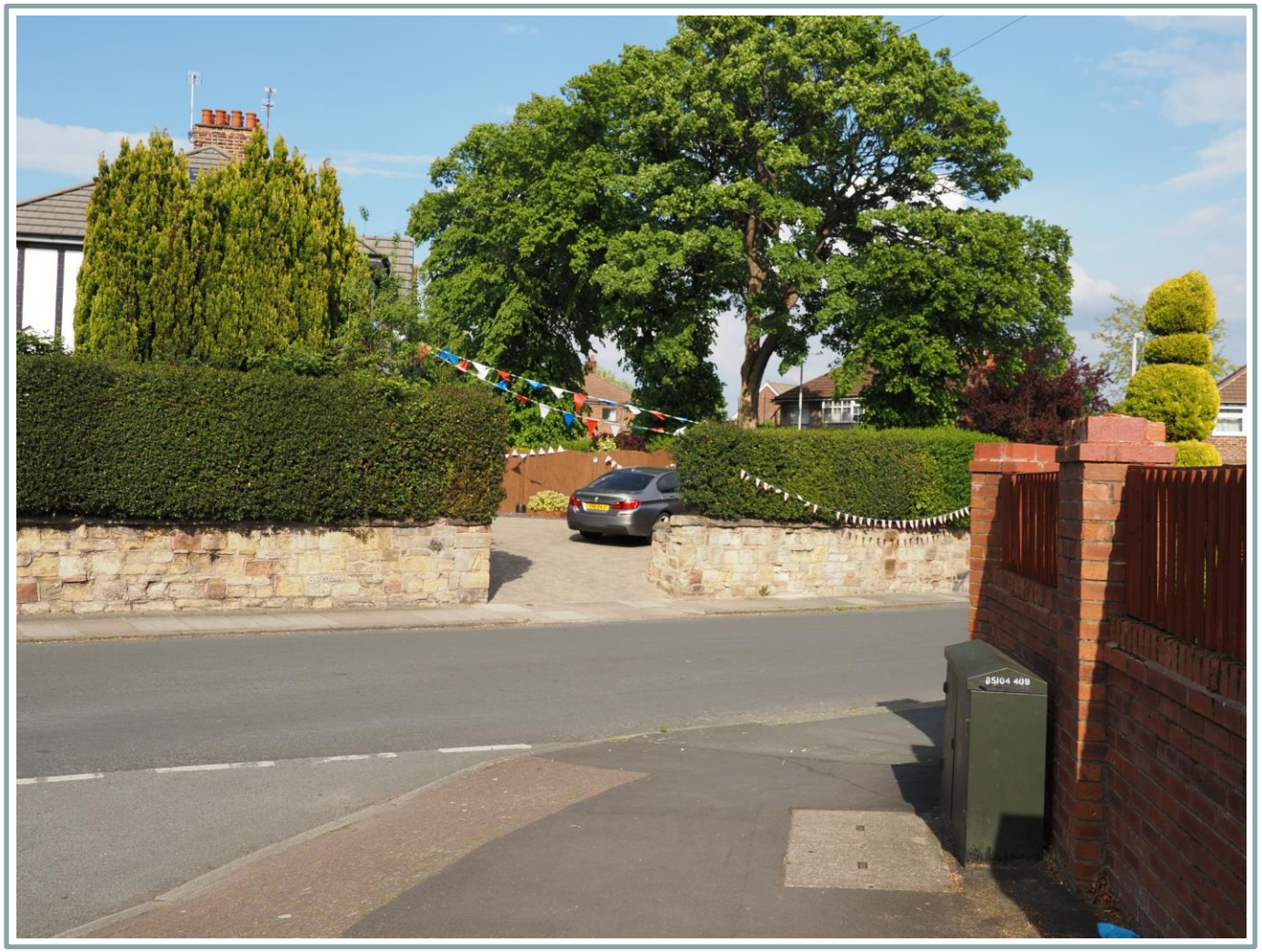

Location O

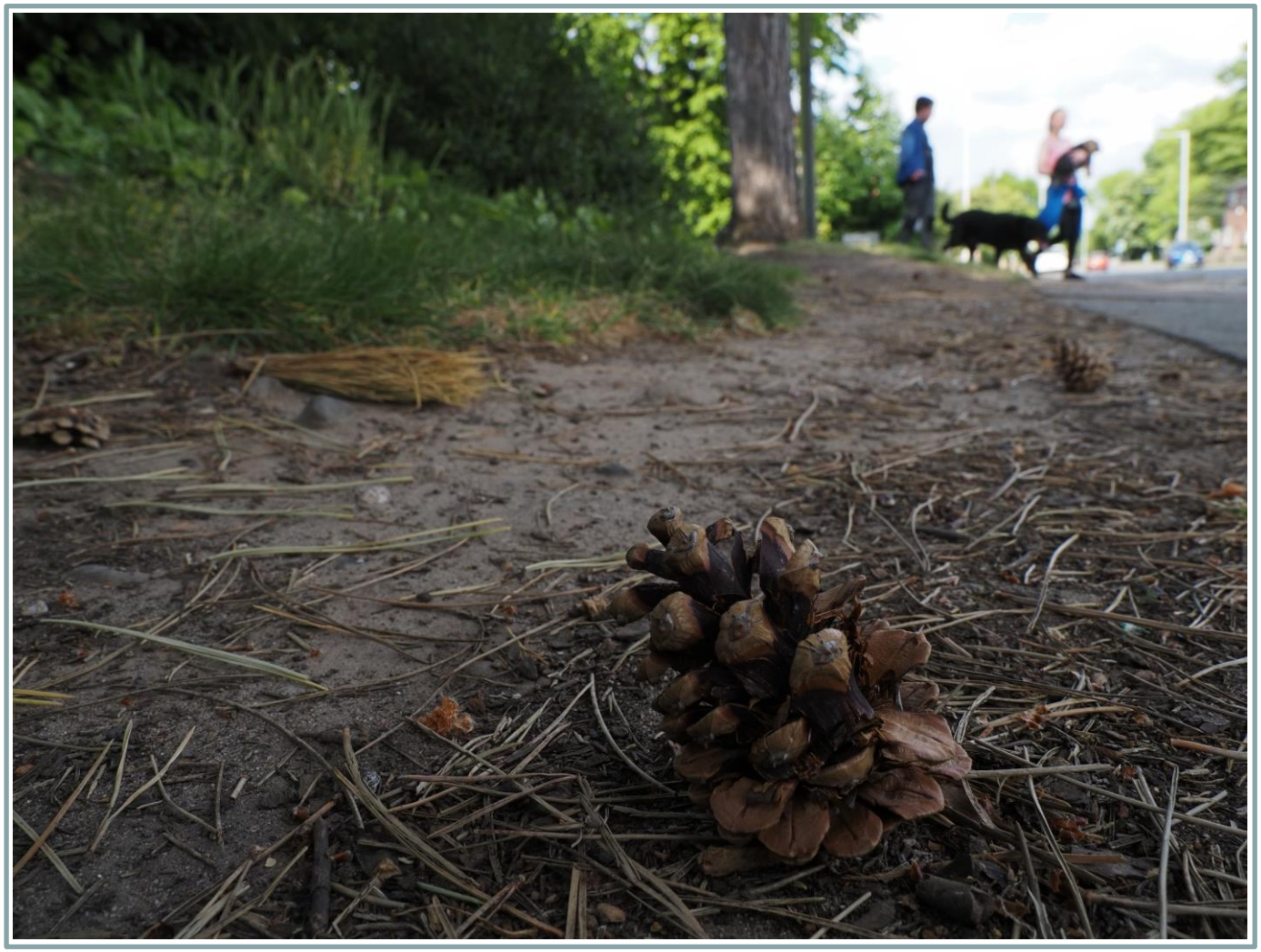

Location O

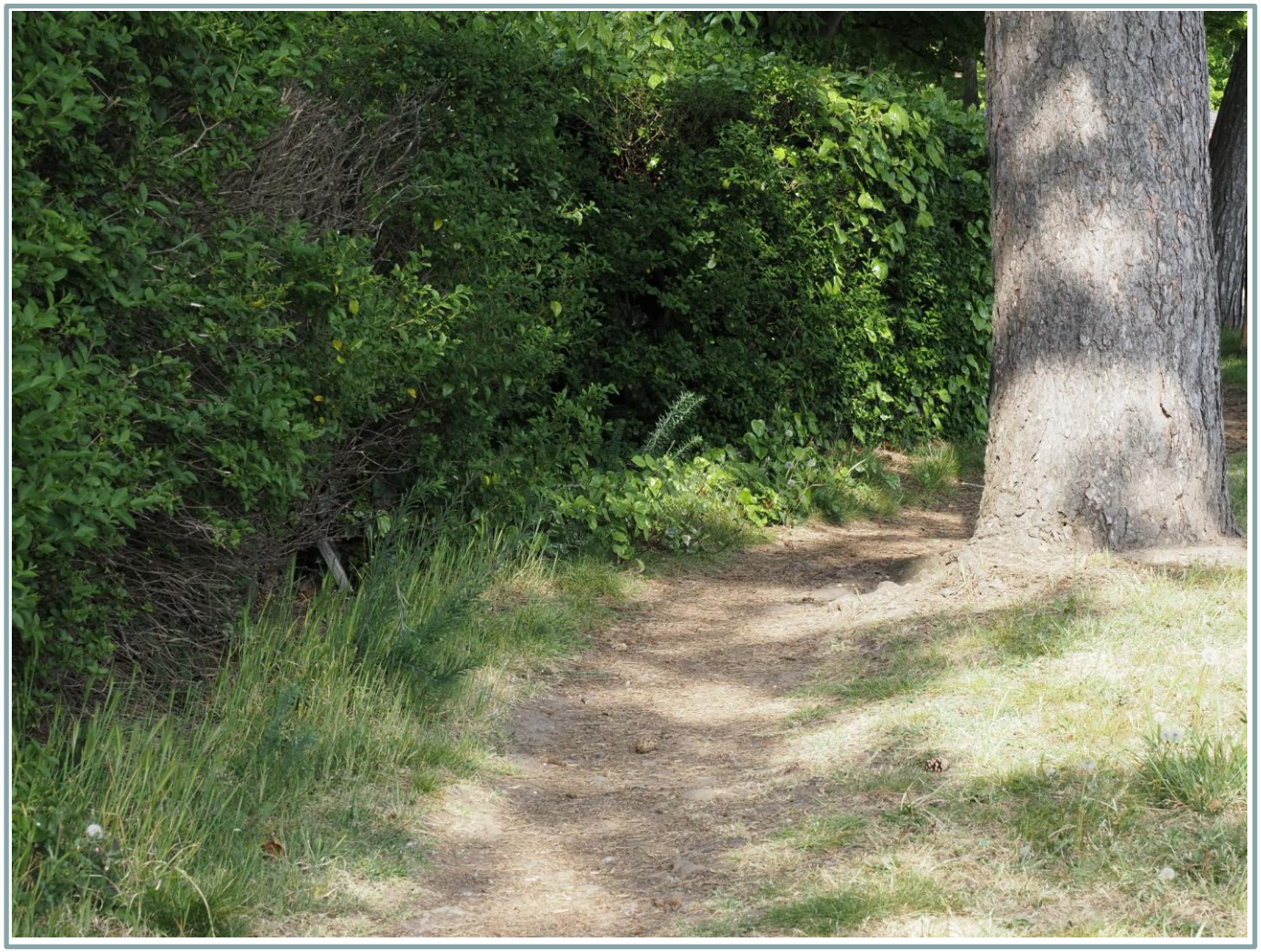

Location O

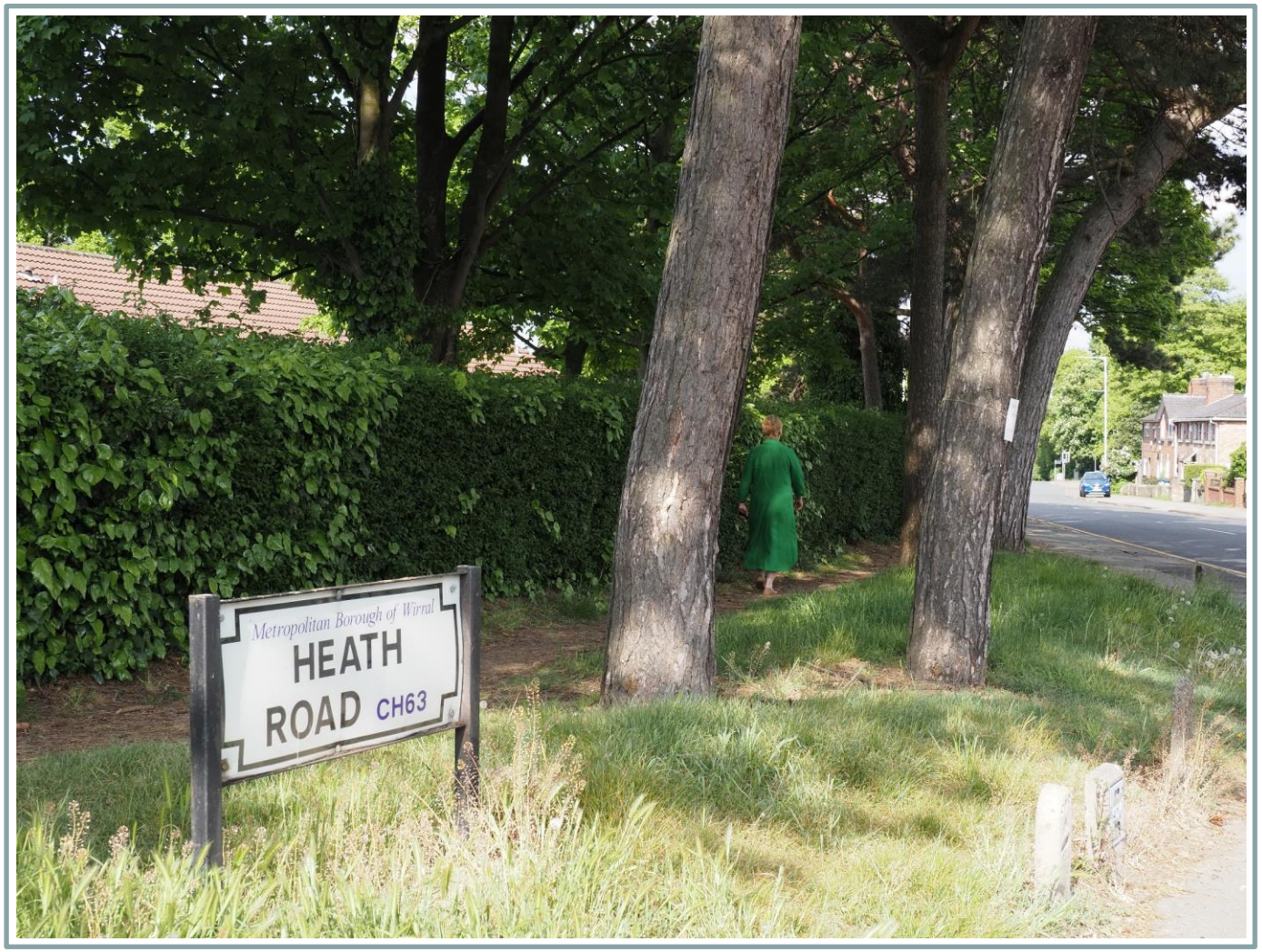

Location P

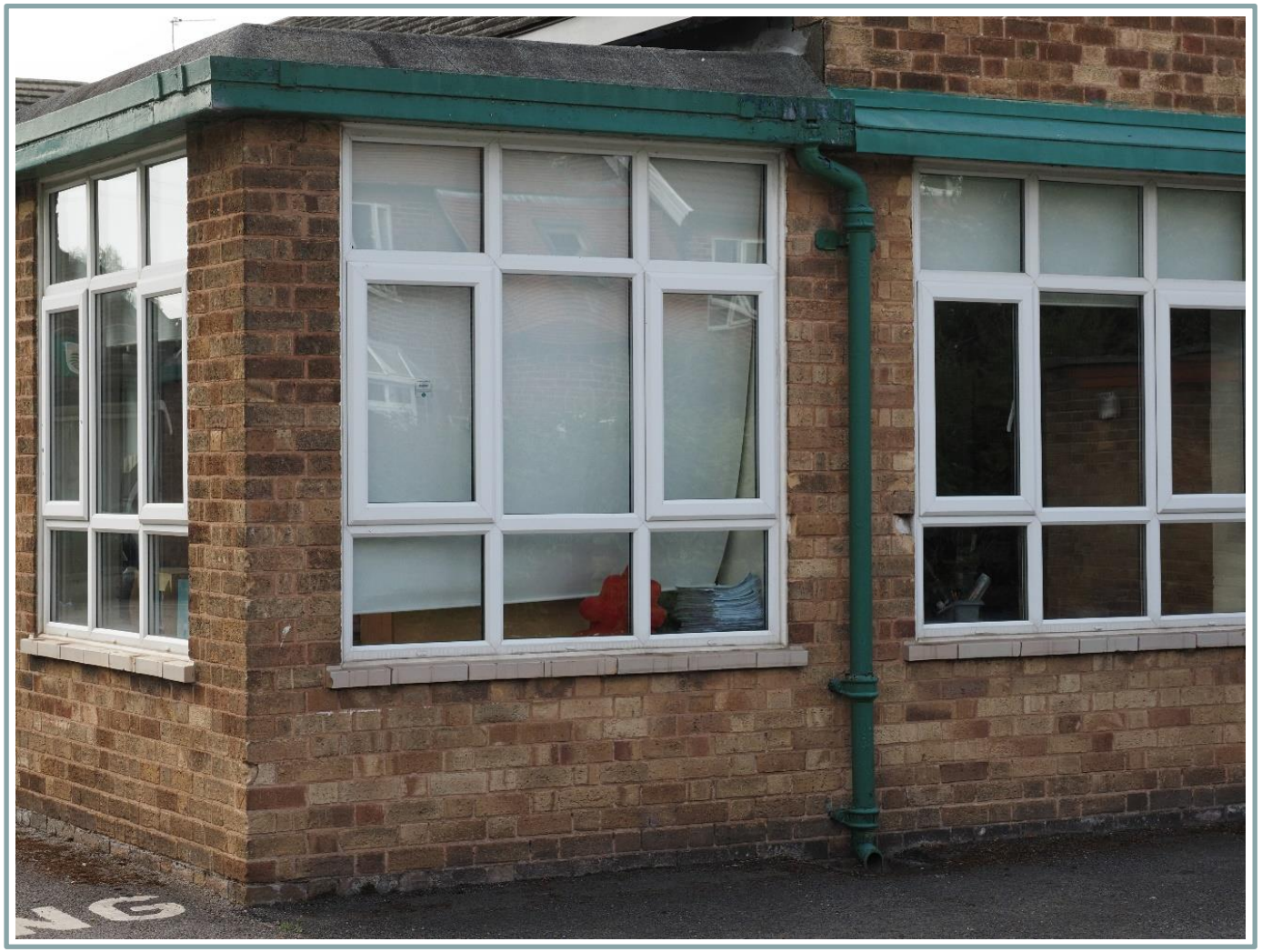

Location P

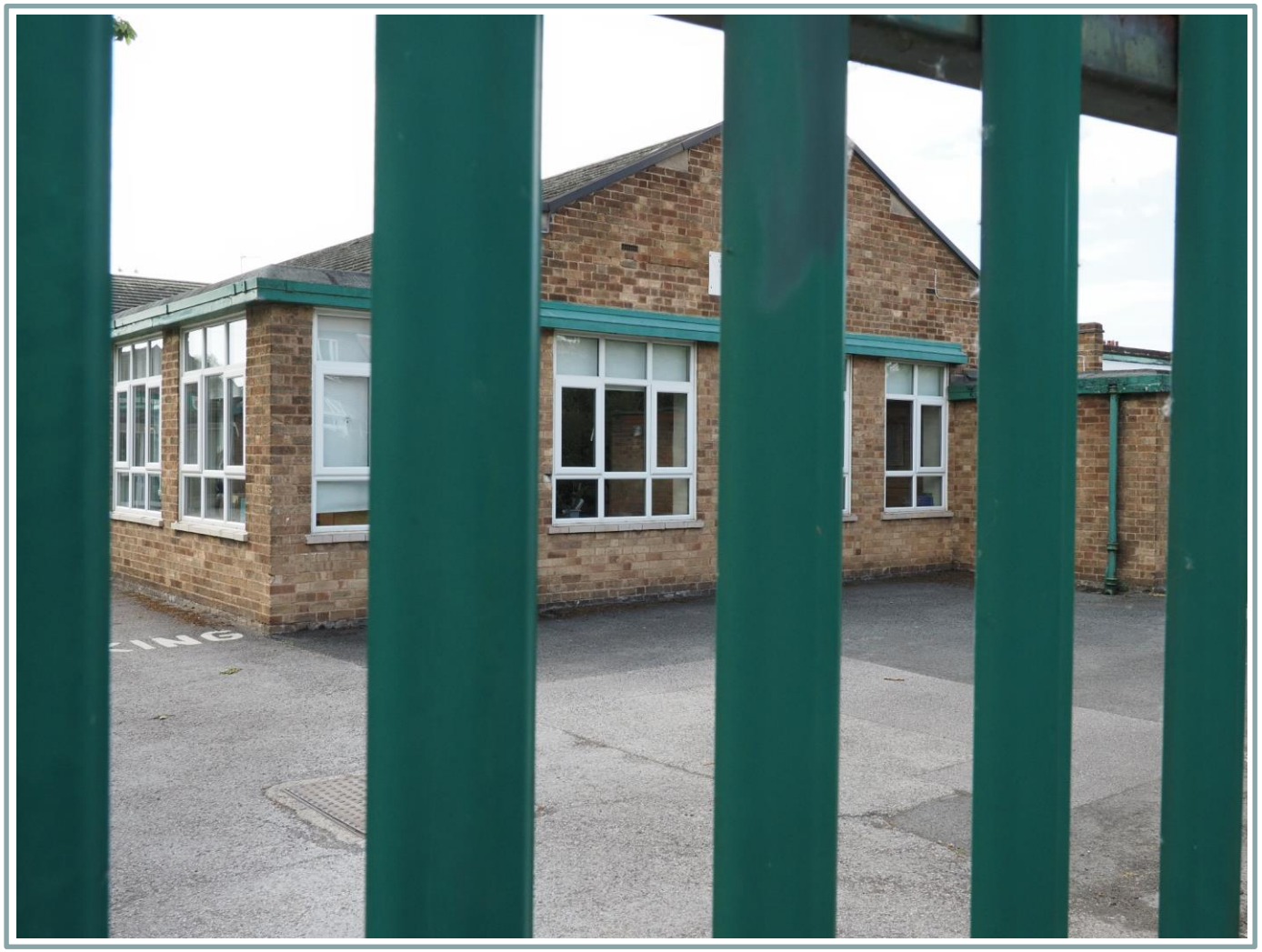

Location P

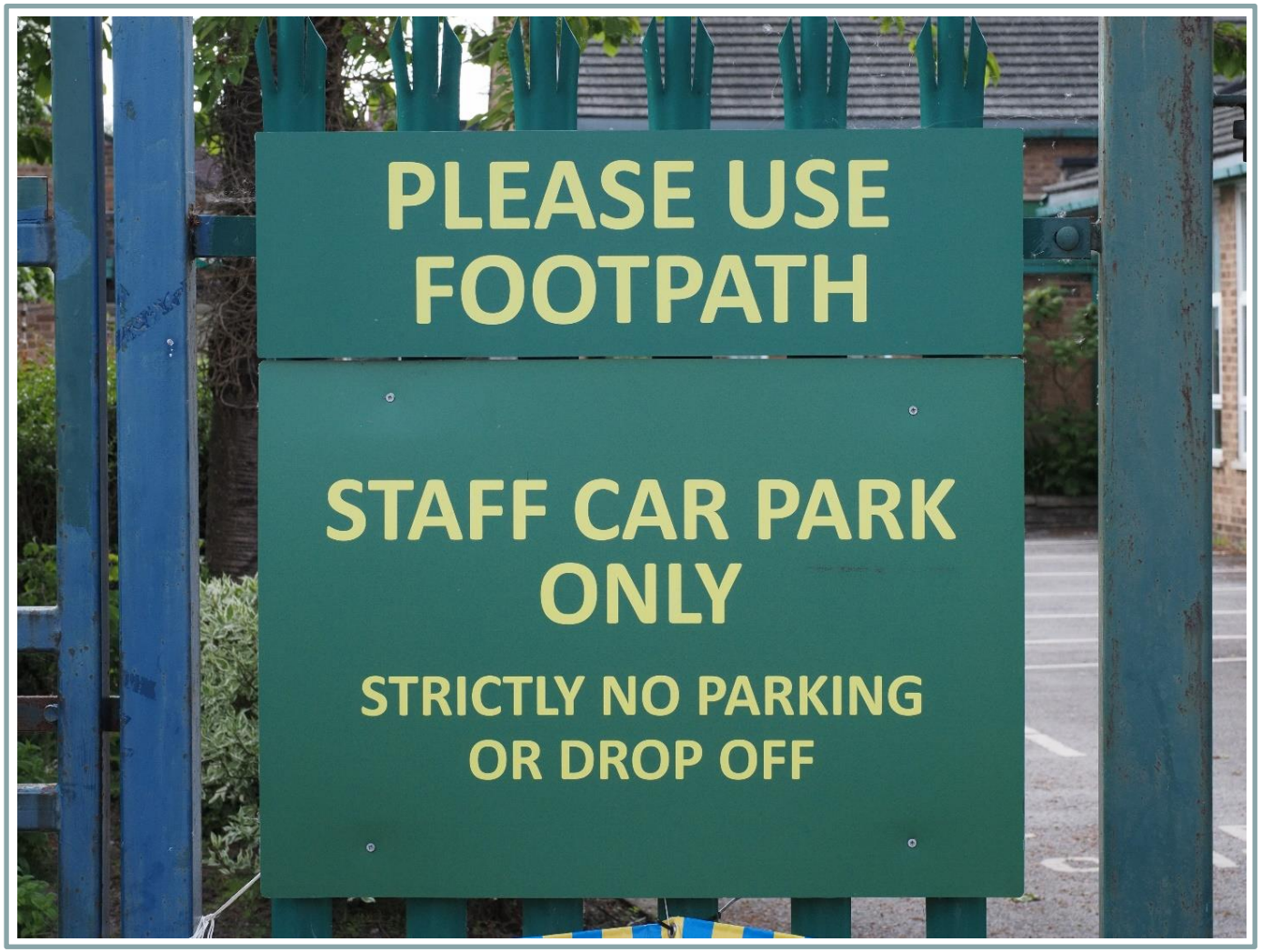
PLEASE USE
FOOTPATH
STAFF CAR PARK
ONLY
STRICTLY NO PARKING
OR DROP OFF

Location P

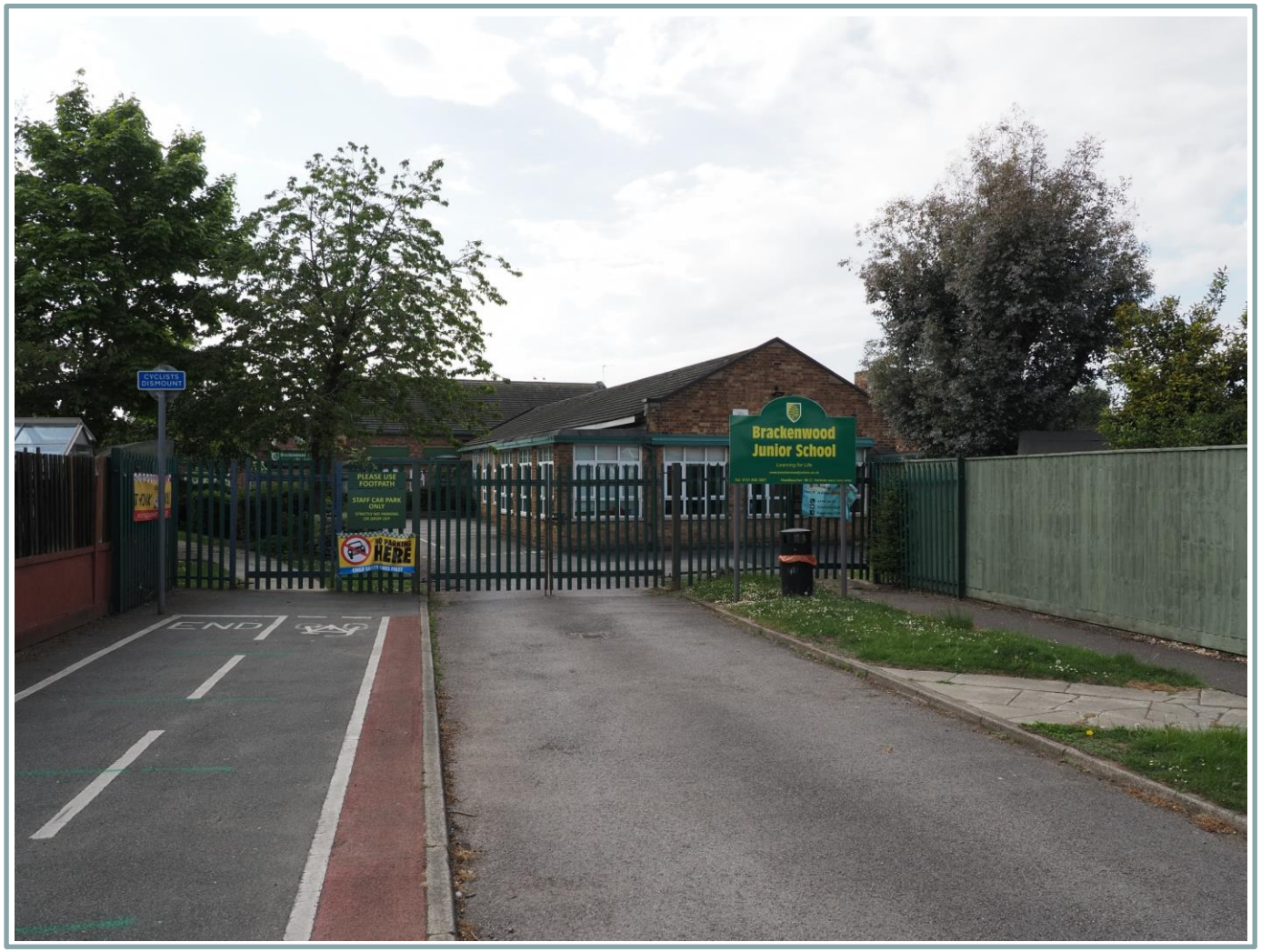
CYCLISTS DISMOUNT
PLEASE USE FOOTPATH
STAFF CAR PARK ONLY
PARKING HERE
END
Brackenwood Junior School

Location Q

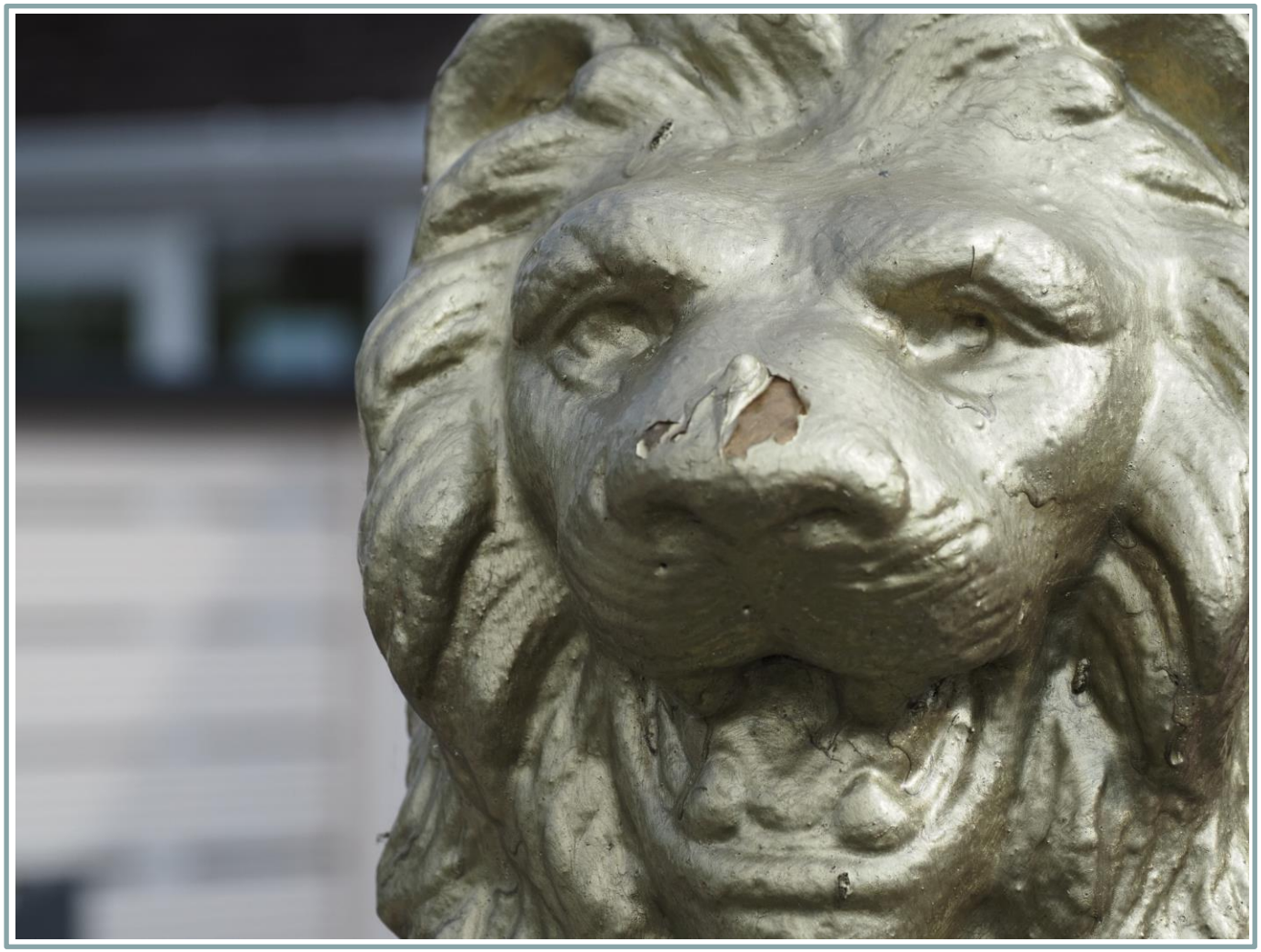

Location Q

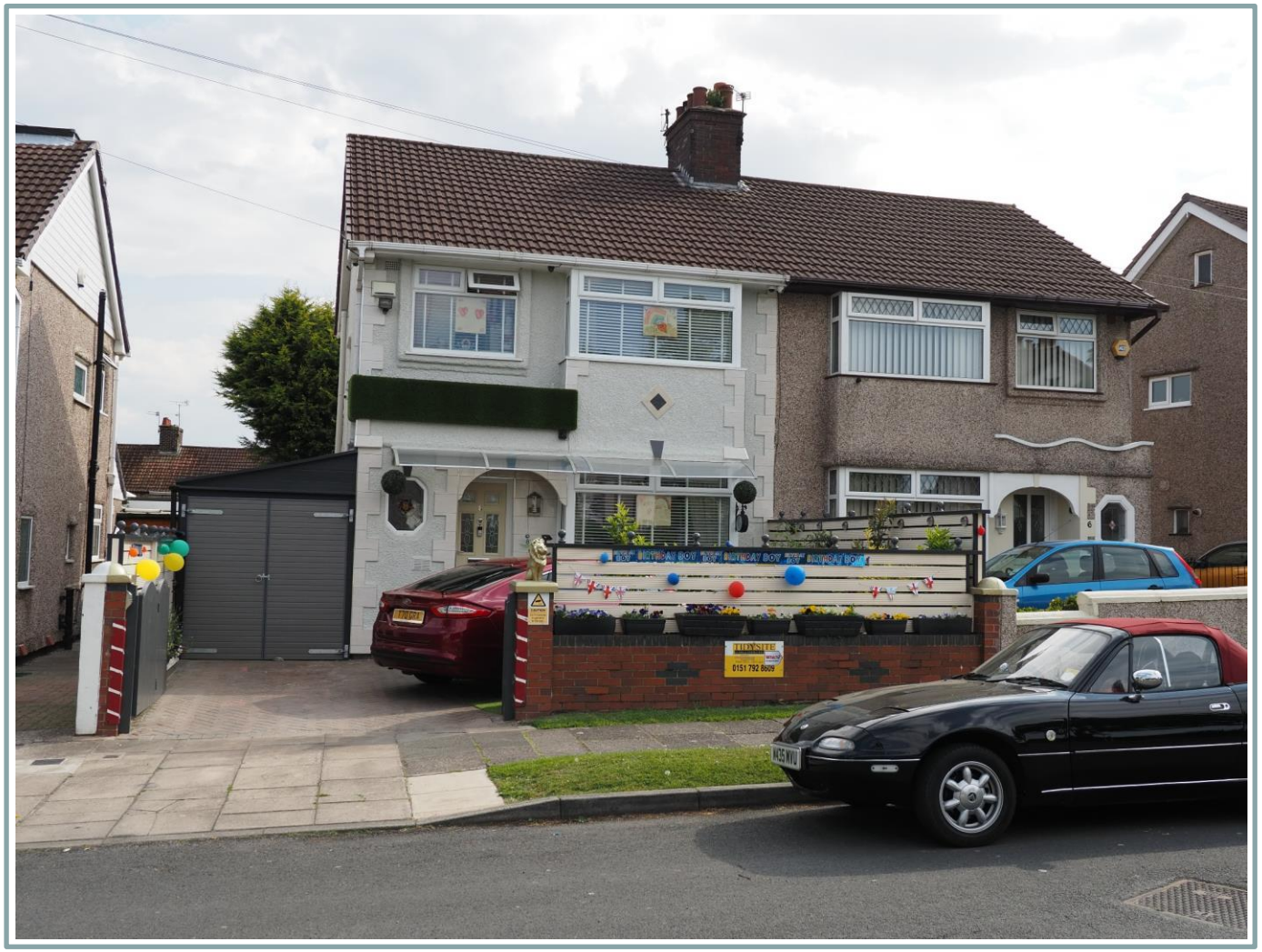

Location R

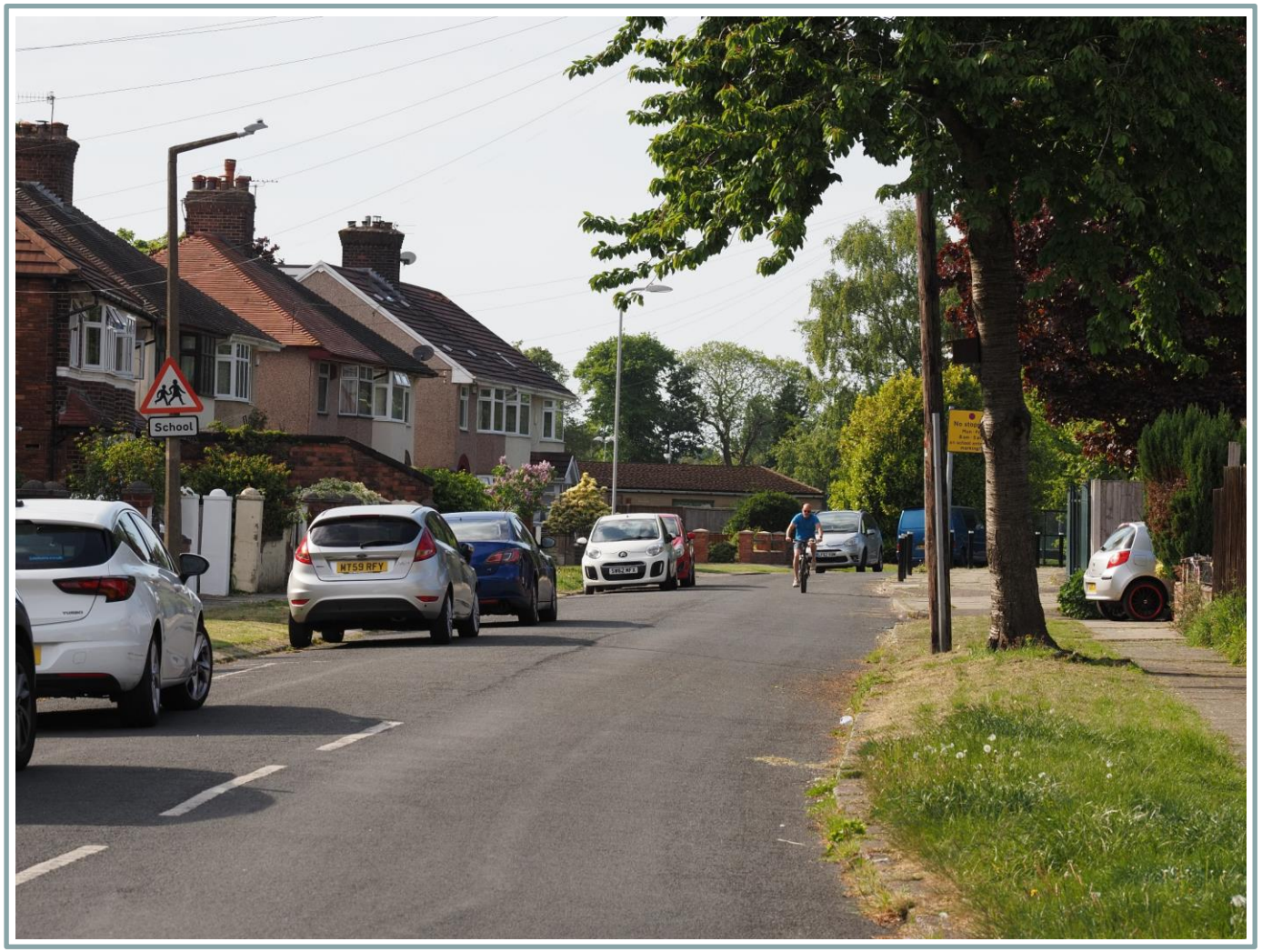

Location R

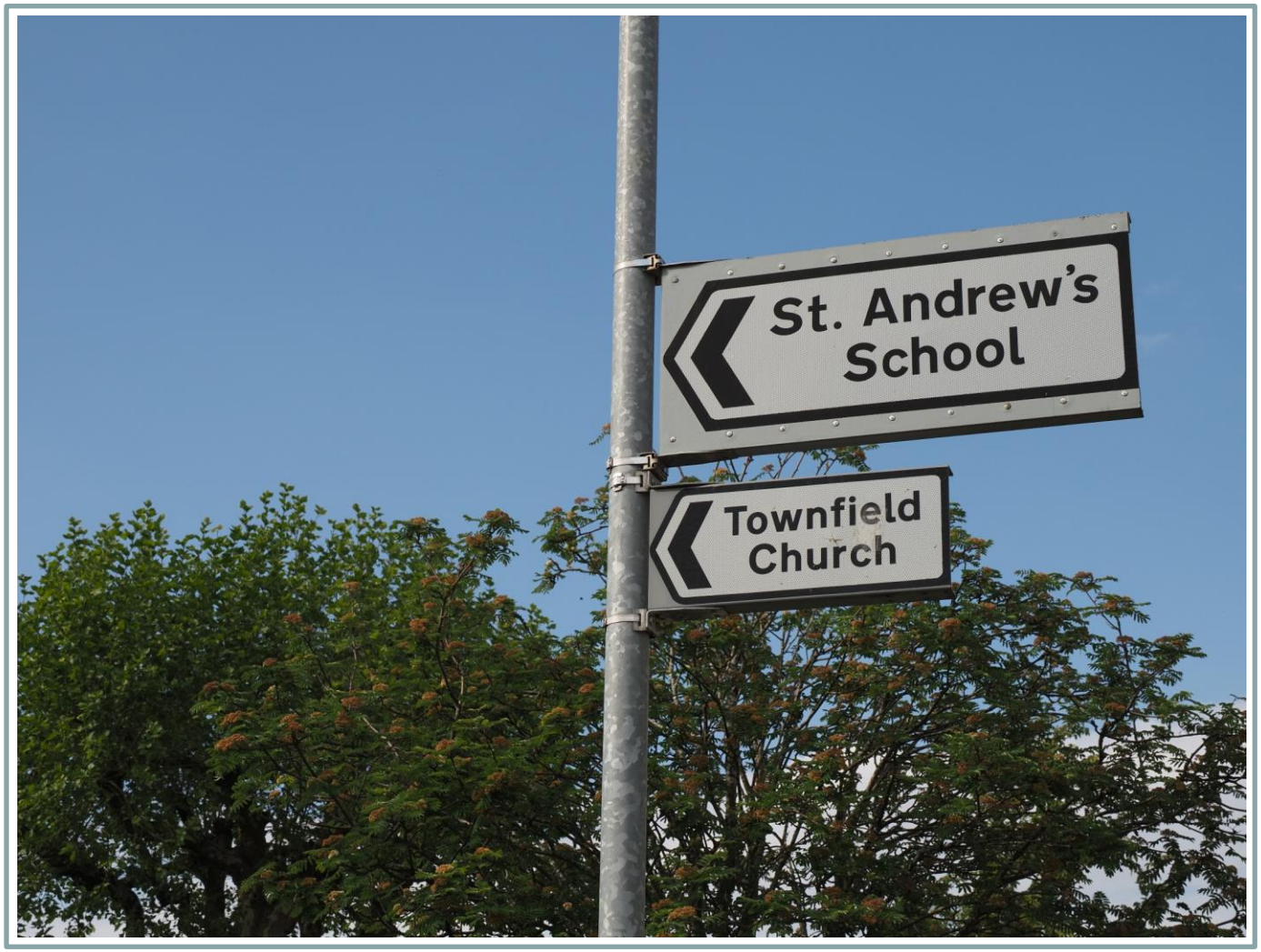

Location S

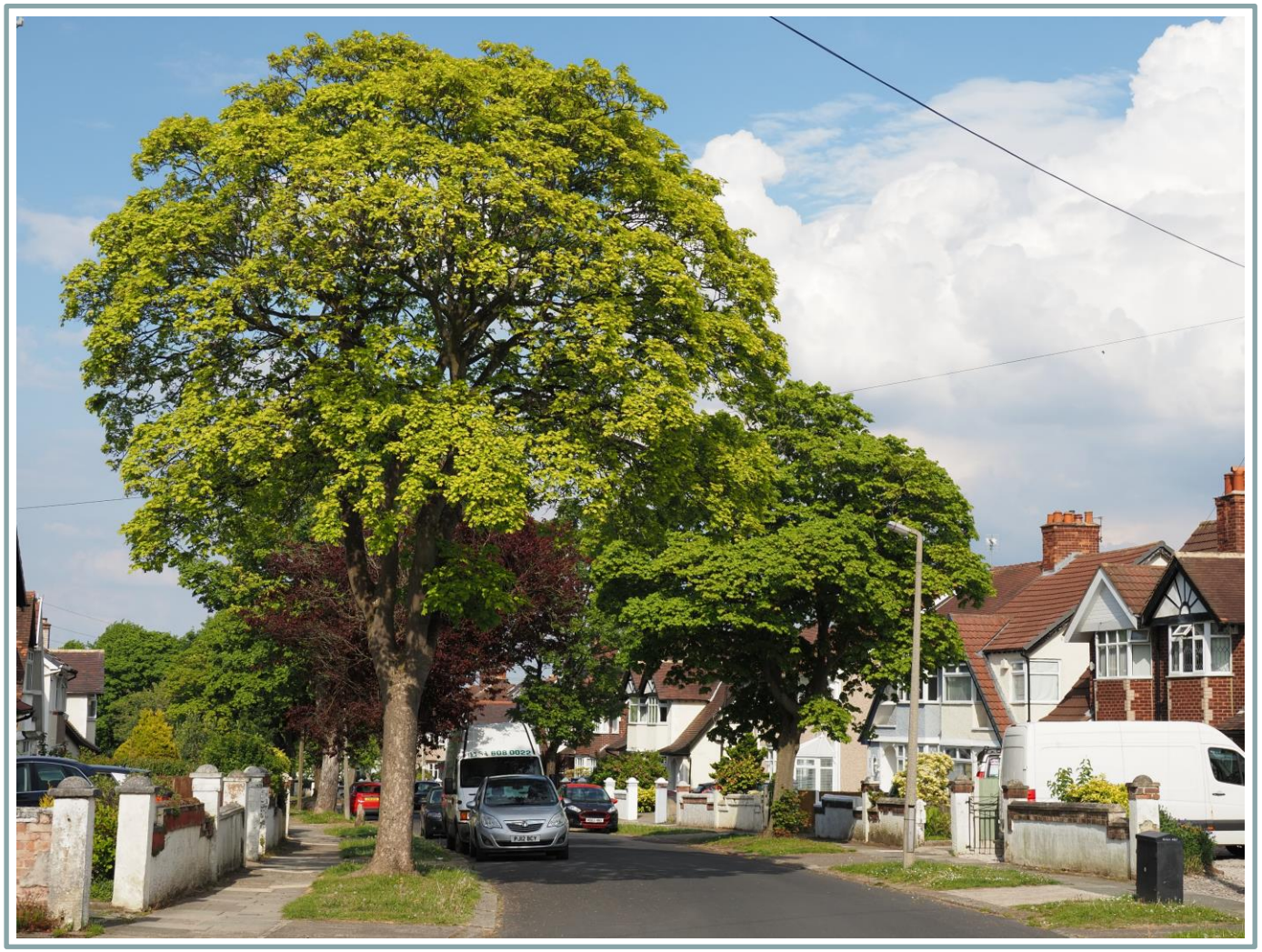

Location S

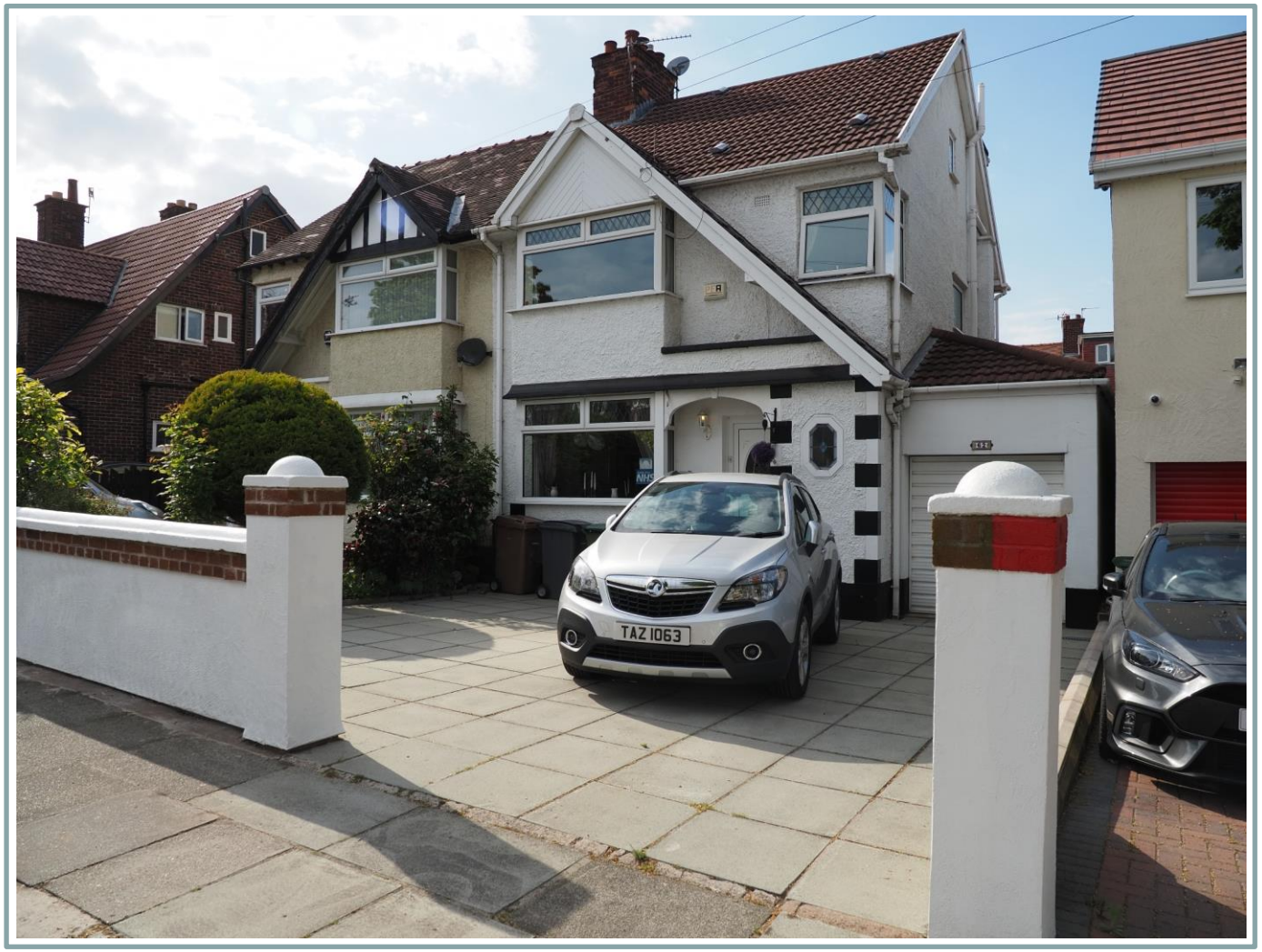

Location S

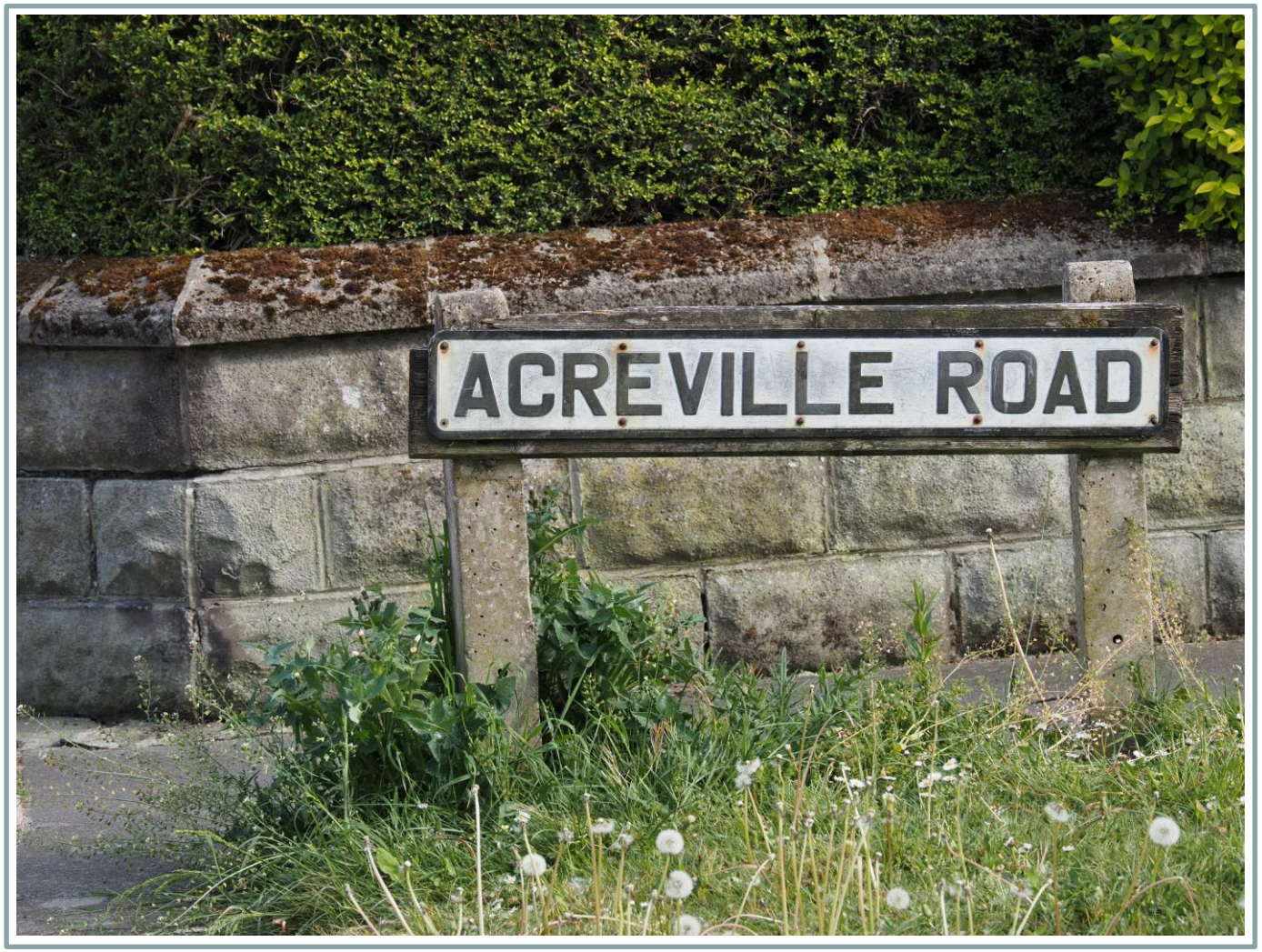

Location T

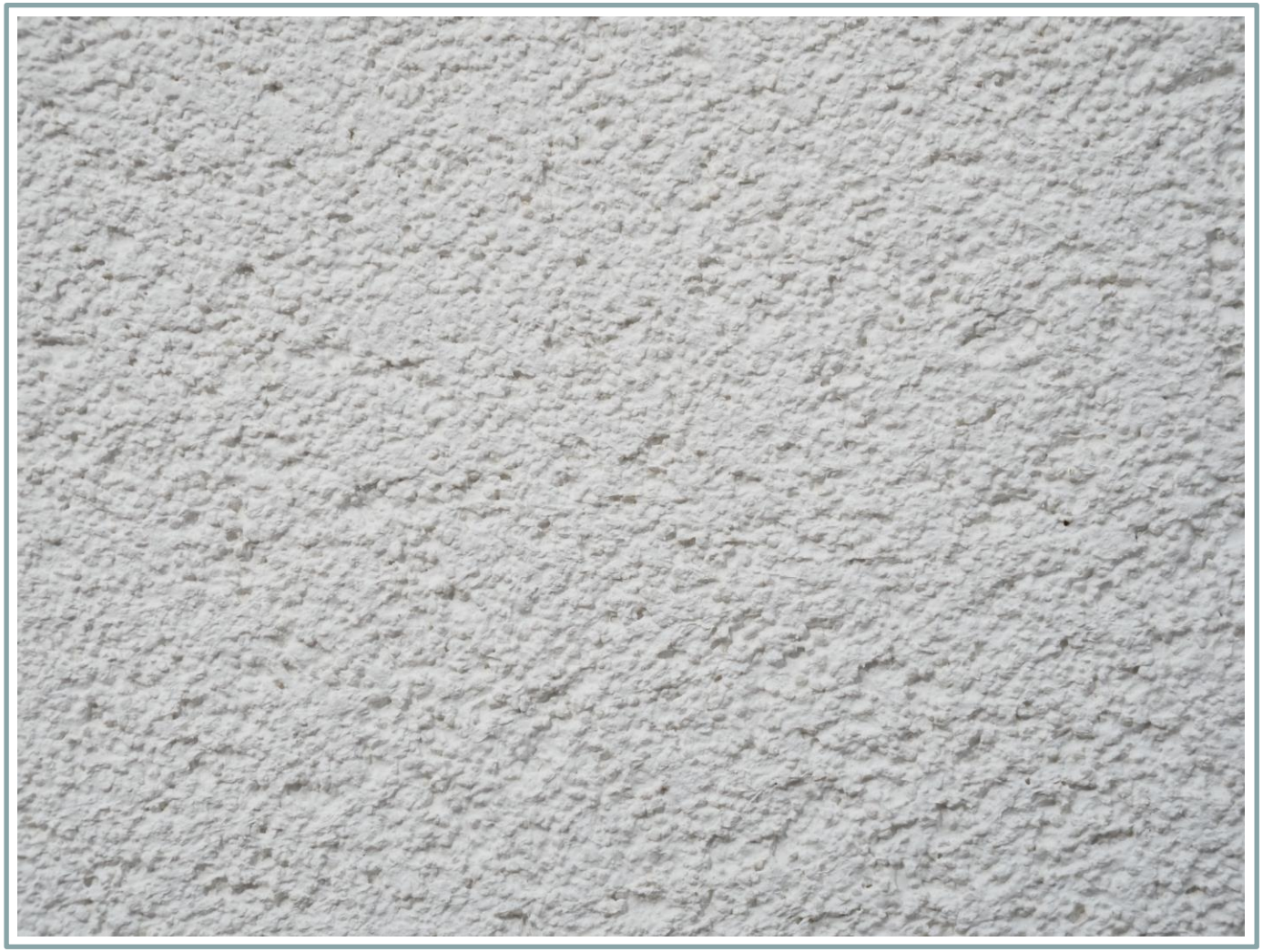

Location T

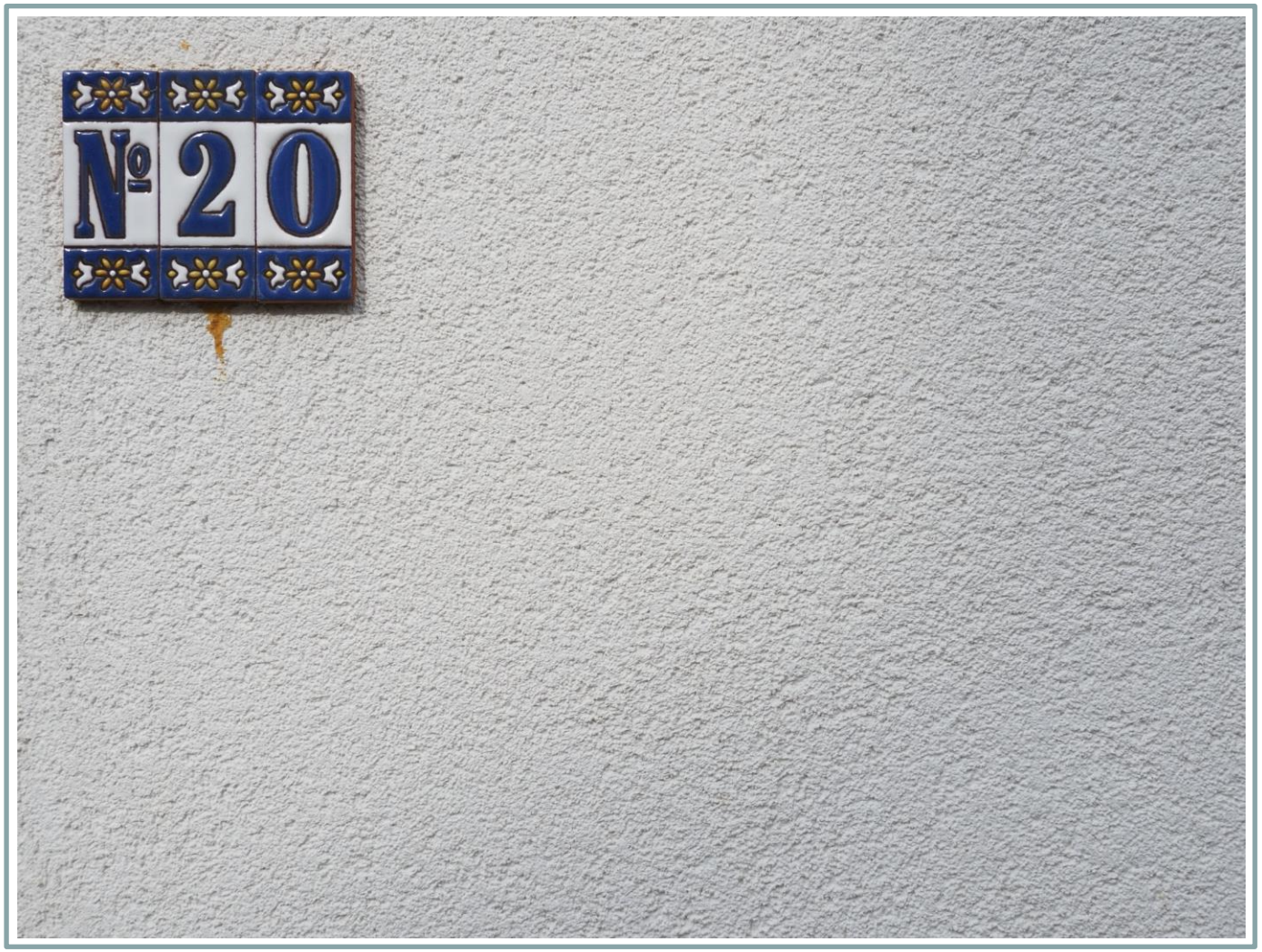

Answers

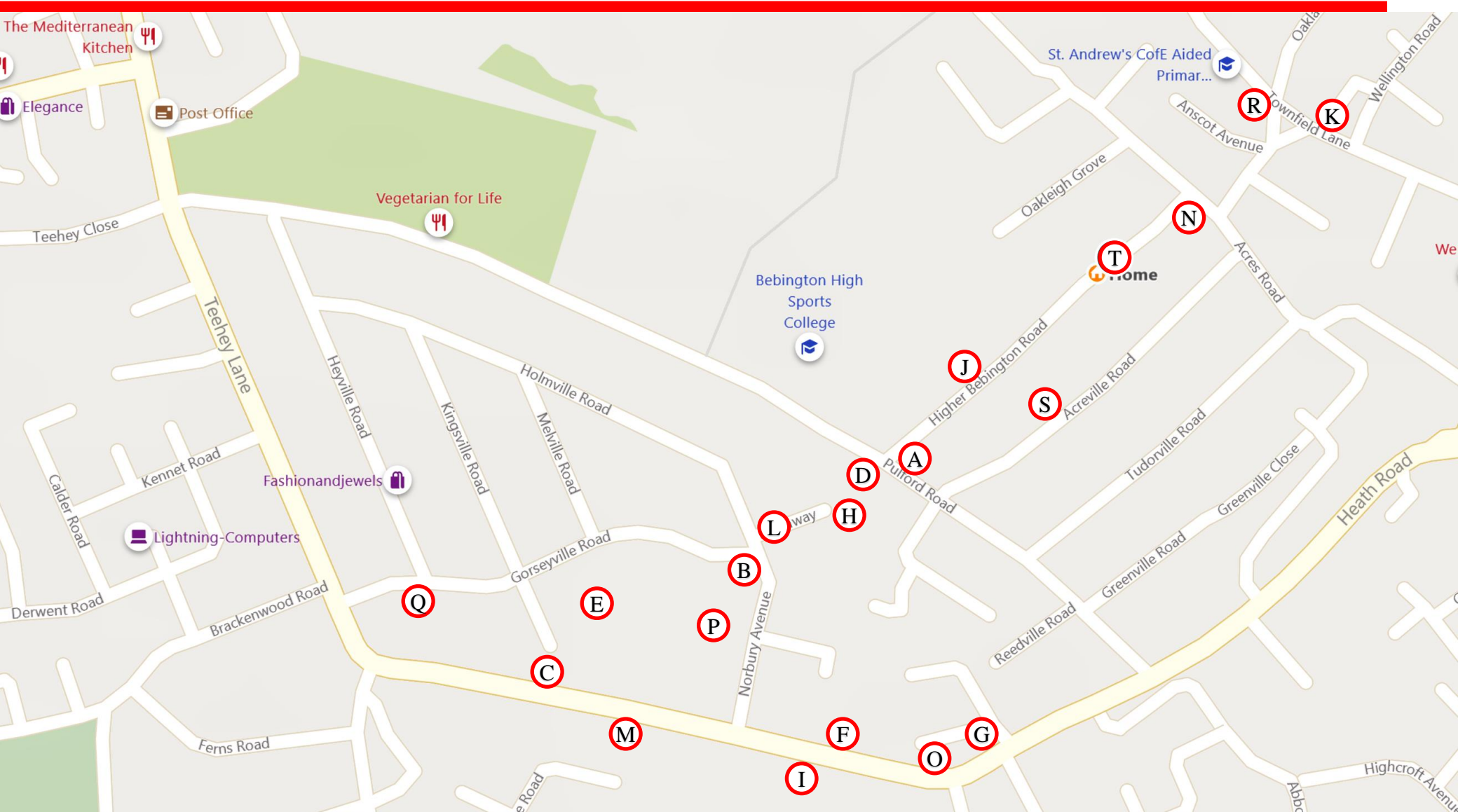
The Mediterranean Kitchen
Elegance
Post Office
Vegetarian for Life
Teehey Close
Teehey Lane
Heyville Road
Kingsville Road
Melville Road
Holmville Road
Bebington High Sports College
St. Andrew's CofE Aided Primar...
Oakleigh Grove
Anscot Avenue
Townfield Lane
Wellington Road
Acres Road
Higher Bebington Road
Acreville Road
Tudorville Road
Greenville Close
Greenville Road
Heath Road
Pulford Road
Kennet Road
Calder Road
Fashionandjewels
Lightning-Computers
Gorseyville Road
Derwent Road
Brackenwood Road
Norbury Avenue
Reedville Road
Ferns Road
Highcroft Avenue
A
B
C
D
E
F
G
H
I
J
K
L
M
N
O
P
Q
R
S
T